*Thelma Gibson Primary*

*First Grade Christmas Term 2020*

*Concept of Numbers Examination*

## A. Put the pictures in the correct position. (1pt. each)

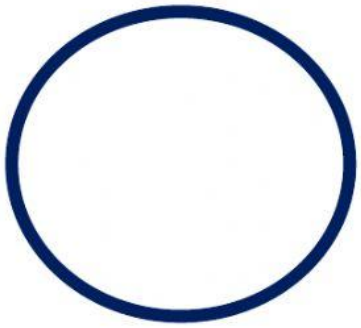

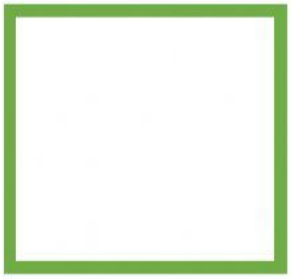

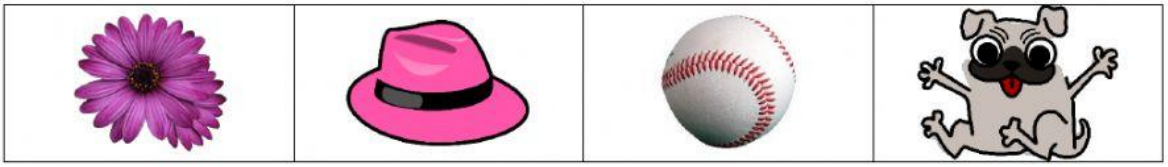

1. Put the flower **in** the circle.
2. Put the hat **between** circle and the square.
3. Put the ball **under** the circle.
4. Put the dog on **top** the square.

## B. Select the number that is called. (1pt. each)

| | | | |
|---|---|---|---|
| *fifteen* | 5 | 15 | 3 |
| *nine* | 9 | 1 | 19 |
| *twelve* | 11 | 7 | 12 |
| *two* | 2 | 4 | 13 |
| *eighteen* | 8 | 18 | 6 |

## C. Count the pictures. Type the amount. (1pt. each)

| | |
|---|---|
| 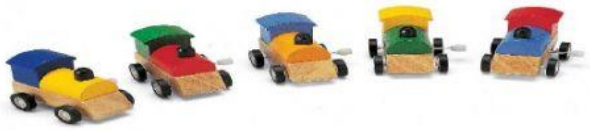 | |
| 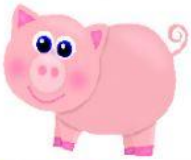 | |
| 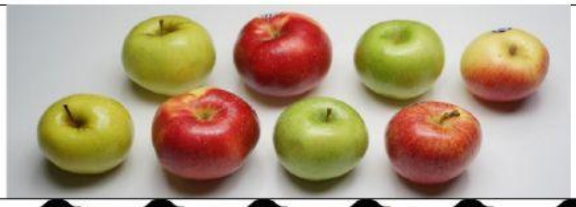 | |
| 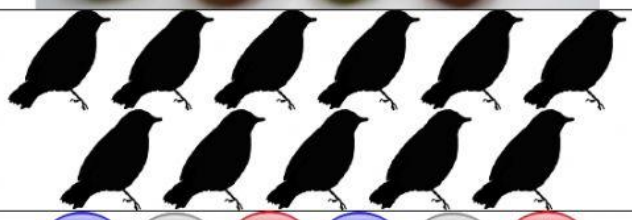 | |
| 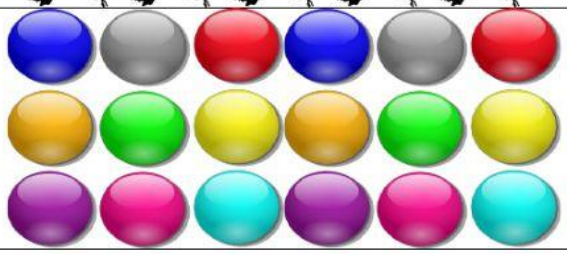 | |

## D. Select the shape that is called. (1pt. each)

| | | |
|---|---|---|
| *triangle* | 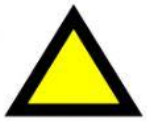 | 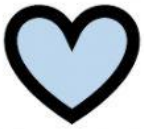 |
| *oval* | 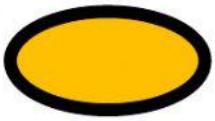 | 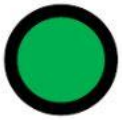 |
| *square* | 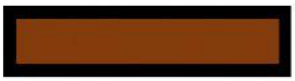 | 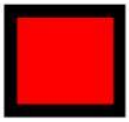 |
| *Rectangular prism* | 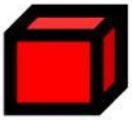 | 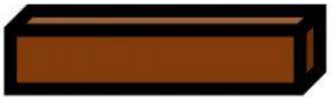 |
| *cylinder* | 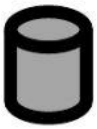 | 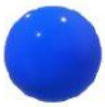 |

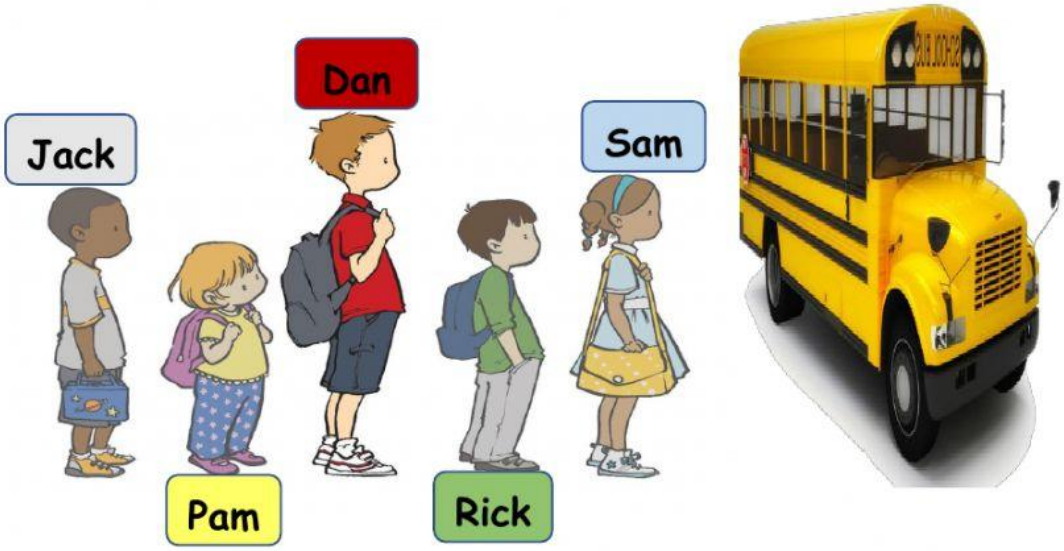


E. Look at the position of the kids. Then drag their name on the correct blank. (1pt. each)

1st _____ 2nd _____

3rd _____ 4th _____

5th _____

F. Count the paperclips. Type how many. (1pt. each)

| | | |
|---|---|---|
| clips | clips | clips |