ESLFLYWORKSHEETS

WHAT TIME IS IT?

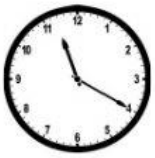	●	●	It's a quarter past six.
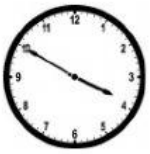	●	●	It's a quarter to five.
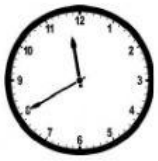	●	●	It's half past five.
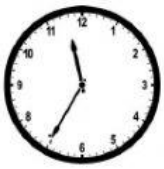	●	●	It's ten to four.
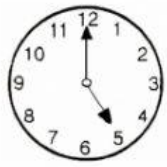	●	●	It's twenty five to twelve.
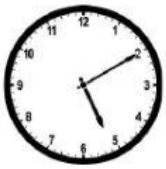	●	●	It's twenty past eleven.
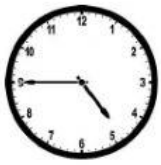	●	●	It's twenty to twelve.
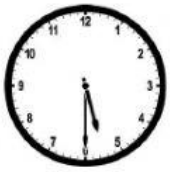	●	●	It's ten past five.
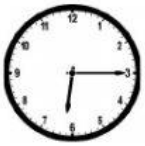	●	●	It's five o'clock.