Mathematics (4 years)

Count and select the box that has less items.

1.

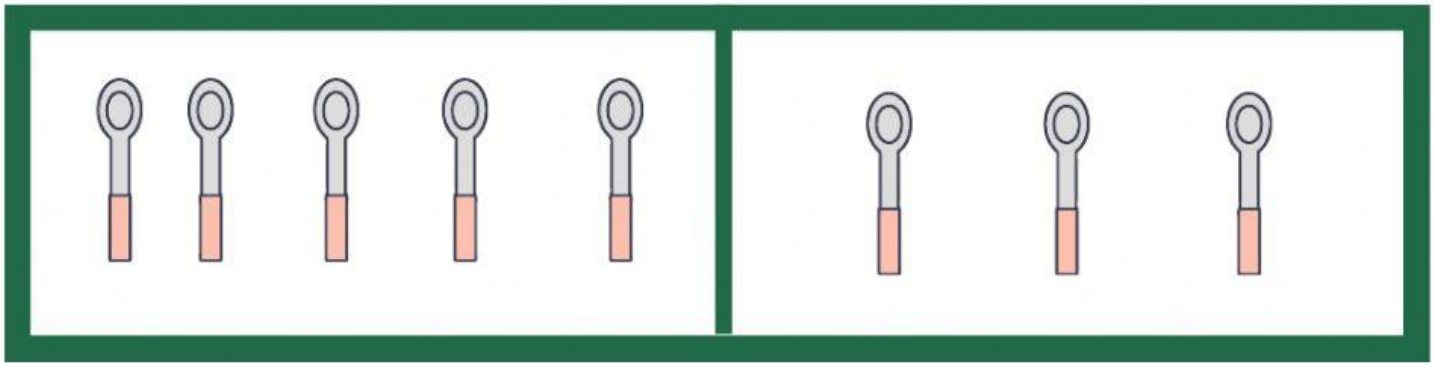

2.

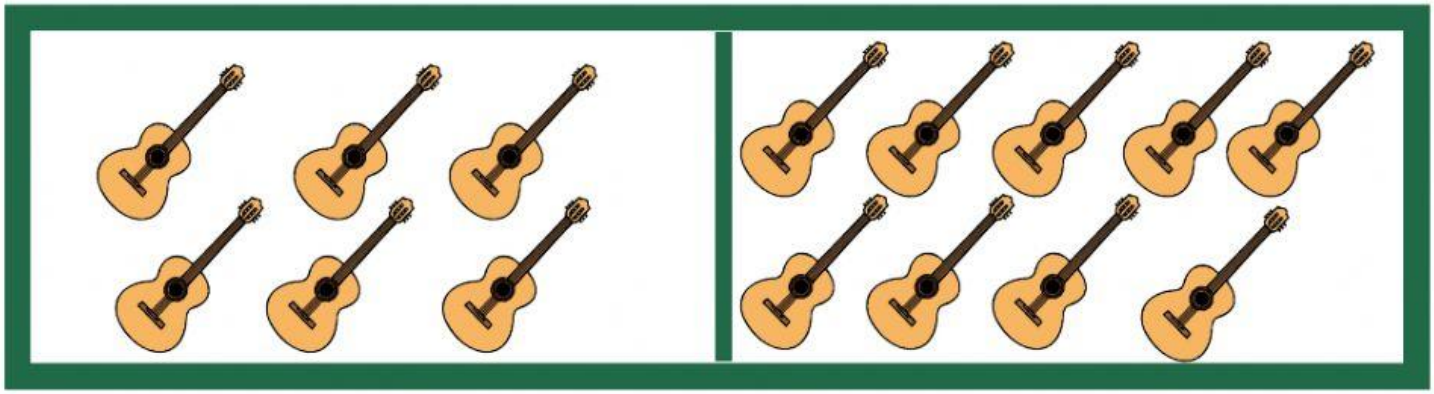

3.

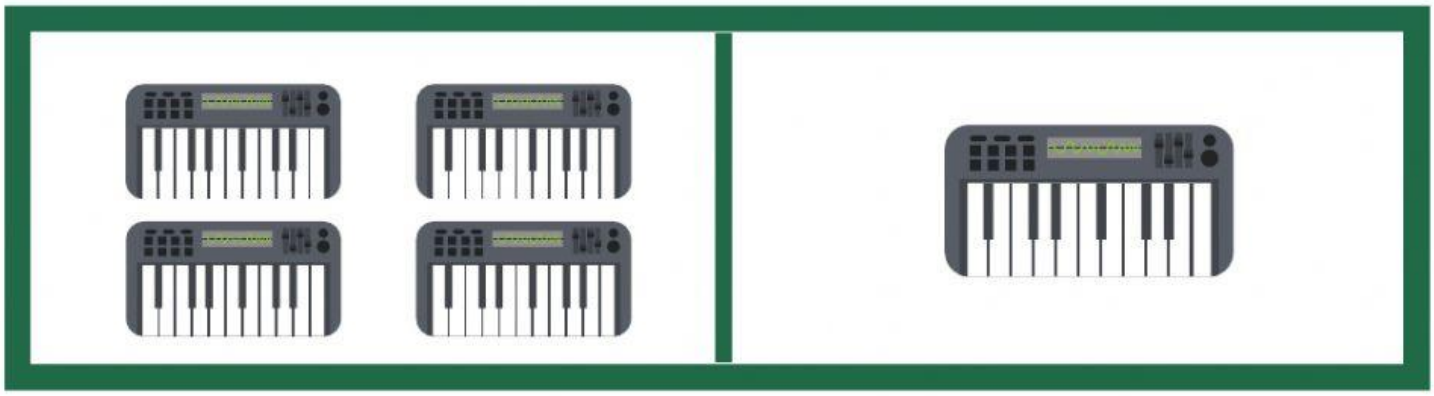