Name: _____

Joining Sets

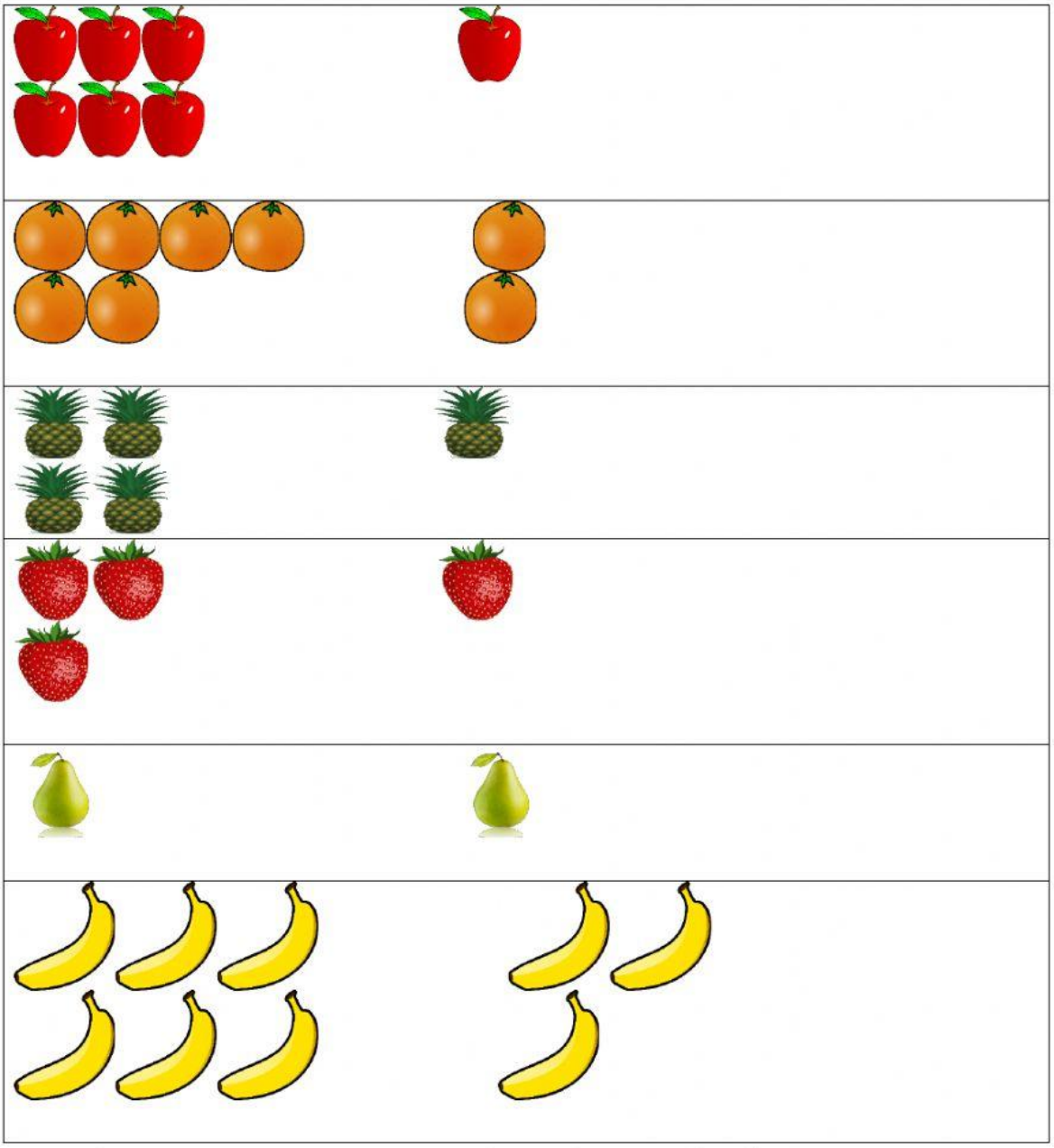

Count the pictures altogether.

Put the correct amount of circles in the box.

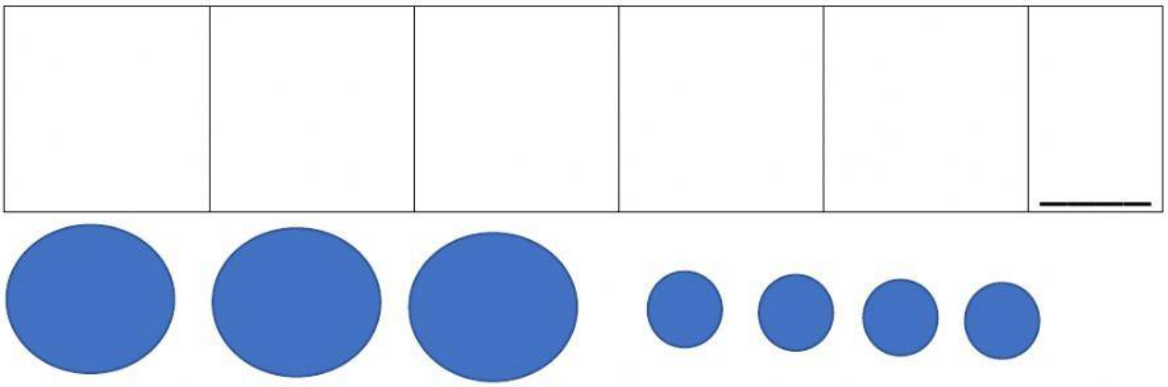

Jan has 2 big balls and 3 small balls. How many in all?