Name: _____

Making Sets

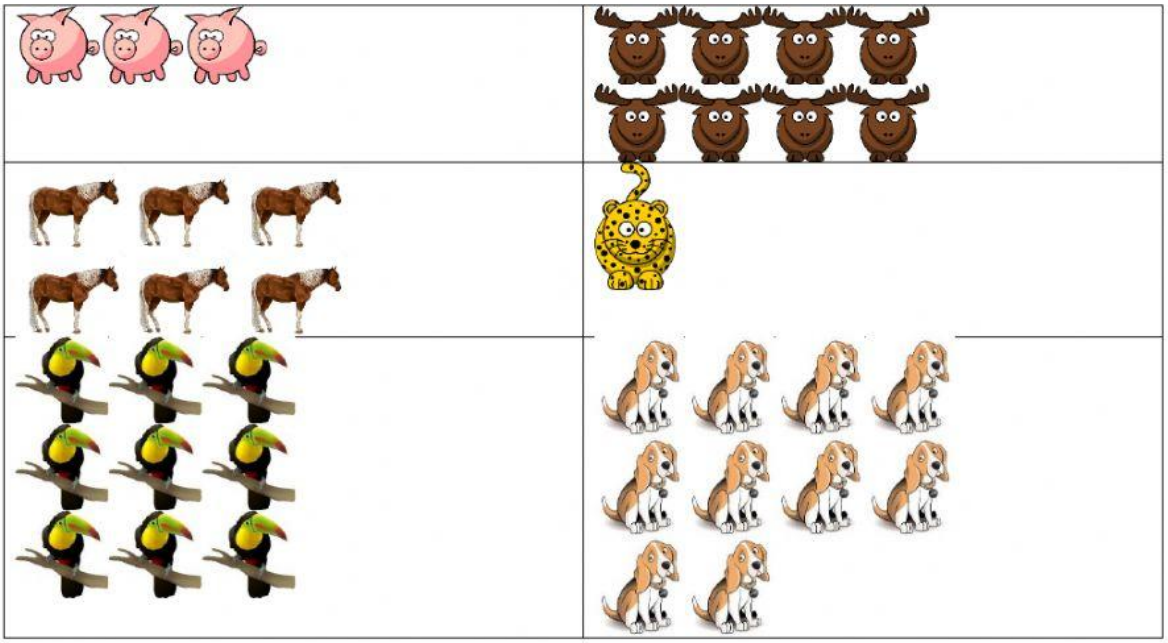

Count the objects. Write the amount.

Missing Numbers

Fill in the missing numbers.

0		2		4
5		7		

Write the answer.

Which number comes between 8 and 10? _____

Which number comes before 3? _____

Which number comes after 6? _____