Name _____

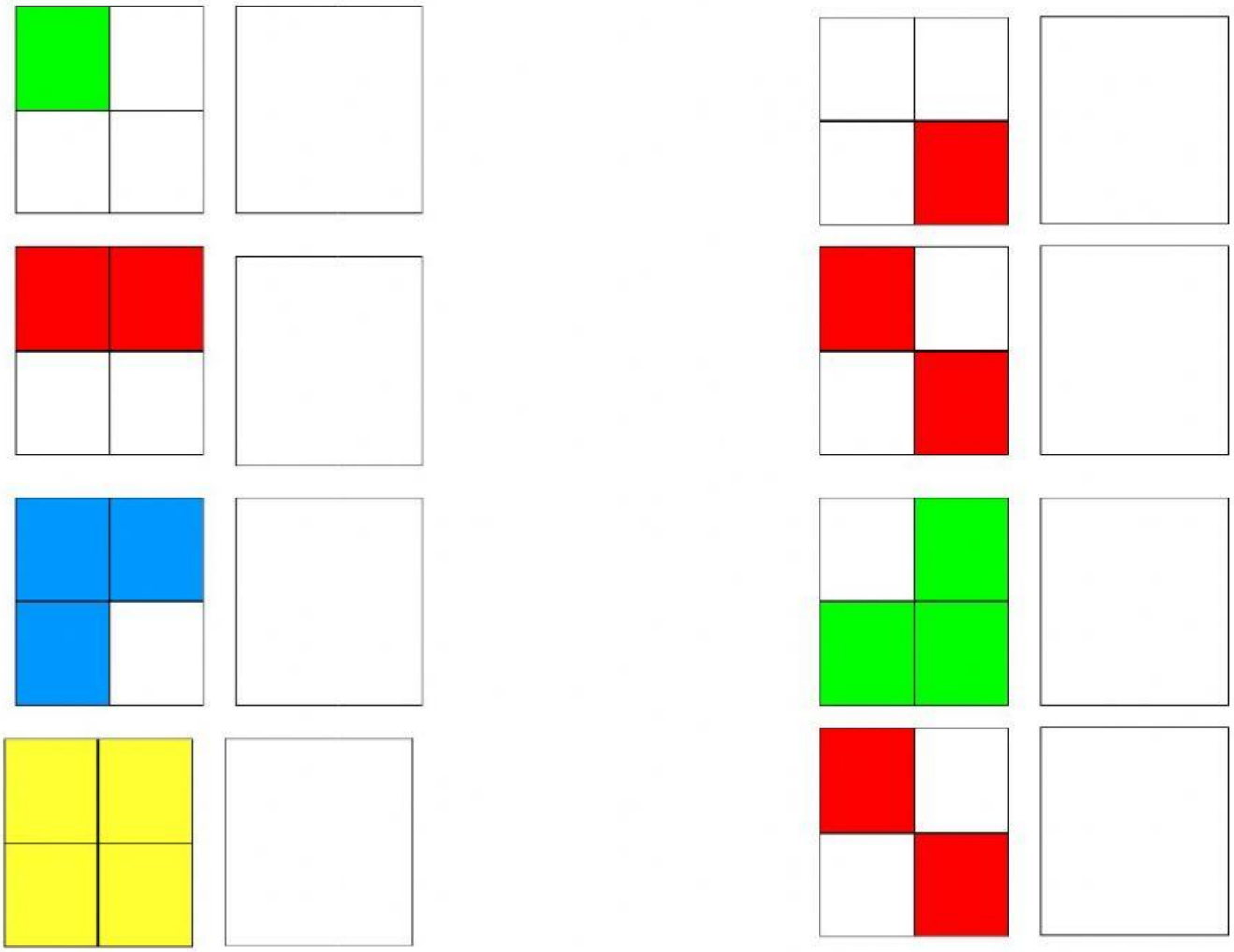

Match the fraction to the picture.

one-fourth $\frac{1}{4}$	two-fourths $\frac{2}{4}$	three-fourths $\frac{3}{4}$	four-fourths $\frac{4}{4}$
one-fourth $\frac{1}{4}$	two-fourths $\frac{2}{4}$	three-fourths $\frac{3}{4}$	two-fourths $\frac{2}{4}$