# Fractions

Complete the chart following the example

| | | |
|---|---|---|
| 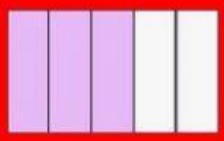 | $\frac{3}{5}$ | Three fifths |
| 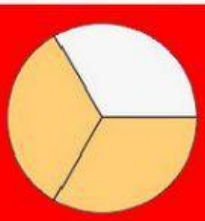 | — | |
| 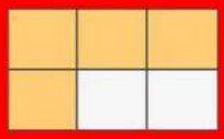 | — | |
| 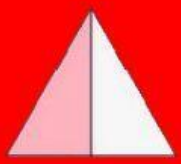 | — | |
| 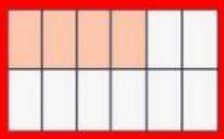 | — | |
| 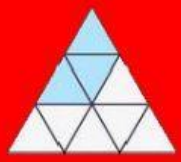 | — | |
| 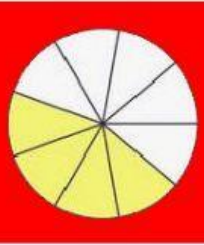 | — | |

LIVEWORKSHEETS

| | | |
|---|---|---|
| 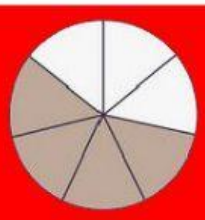 | | |
| 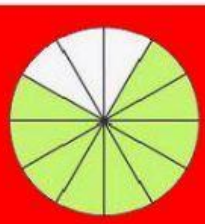 | | |
| 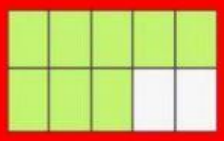 | | |
| 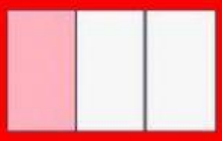 | | |
| 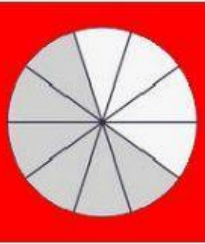 | | |
| 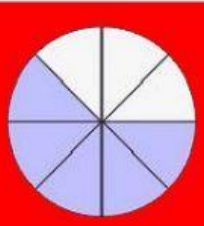 | | |
| 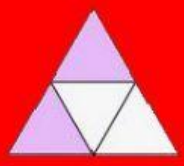 | | |
| 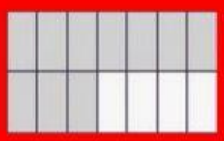 | | |

LIVEWORKSHEETS