Nome: _____ Turma: _____

Do que a planta precisa?

1-

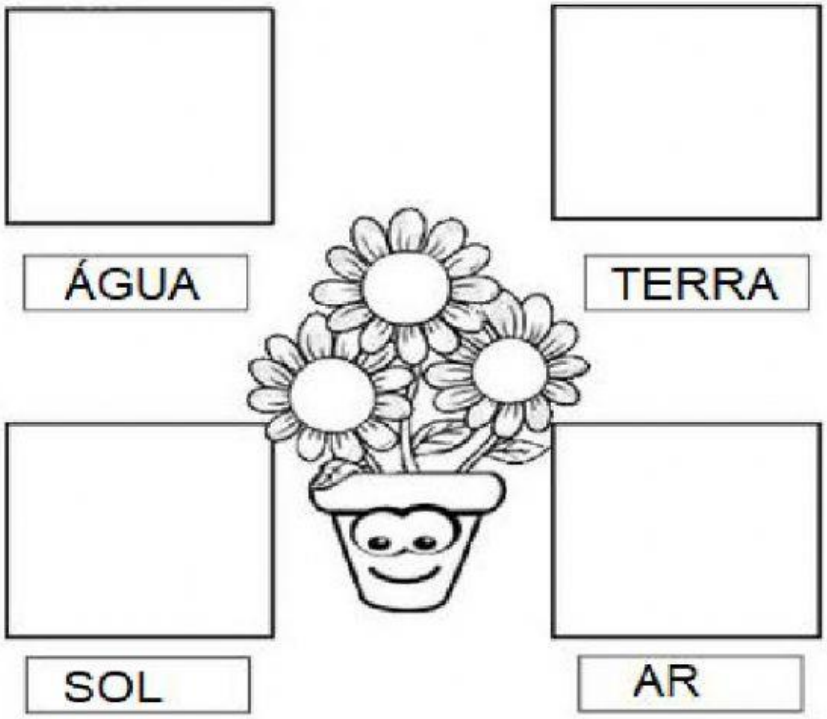

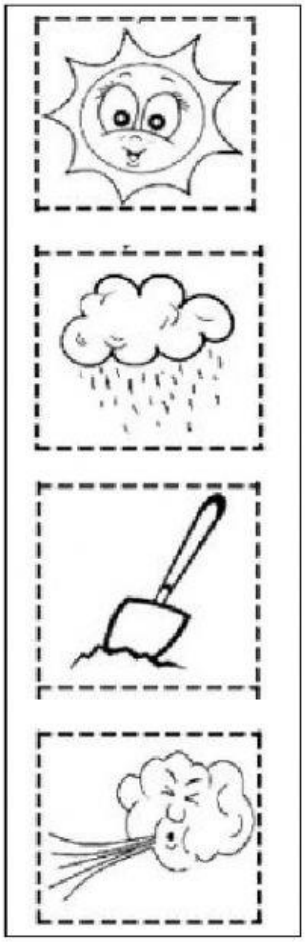

Arraste as figuras para o lugar correto.

2-

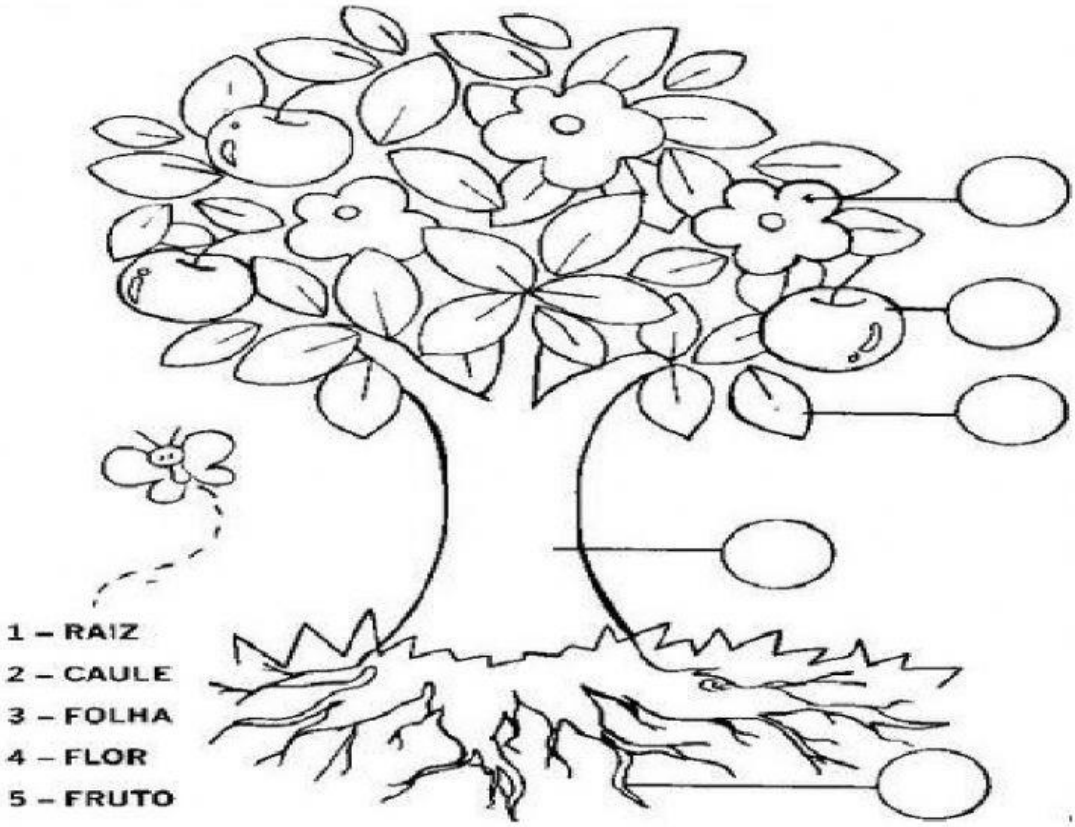

NUMERE CORRETAMENTE AS PARTES DA PLANTA.