ALPHA WISDOM VIDYASHRAM
Senior Secondary School

Sub – Mathematics **Total marks –5**

Subject Enrichment Activity

Observe the shapes given below and write "Y" to the correct place in the table.

	can slide	can roll
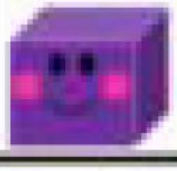		
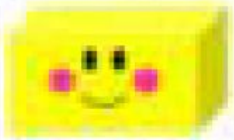		
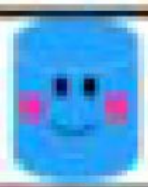		
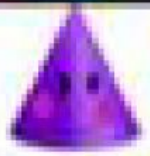		
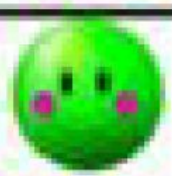		

y

y

y

y

y