Subject- Maths KV NER BAREILLY

Unit- 9
Boxes and Sketches

Q.Match the following :

Column- A	Column - B
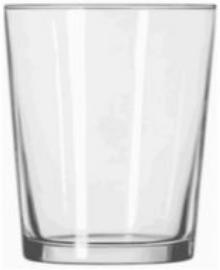	Cube
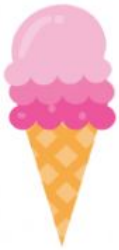	Sphere

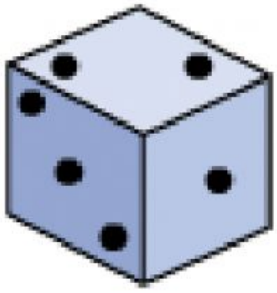	**Cuboid**
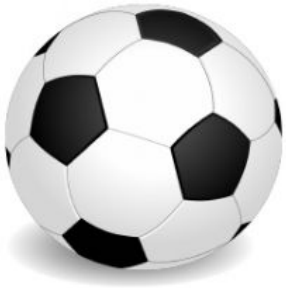	**Cylinder**
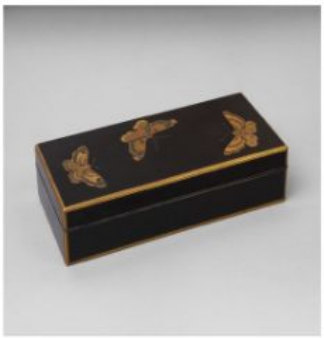	**Cone**

Prepared By - ARCHNA DEVI (PRT)