Colegio San Marino
4° Grade Science Class

SOLUD LIQUID, GAS STATES

1.

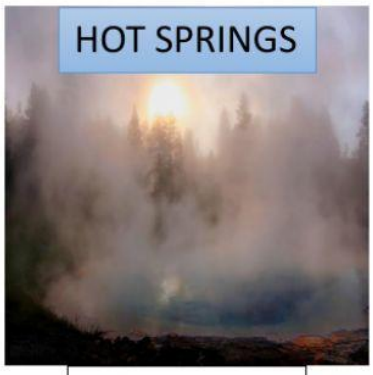

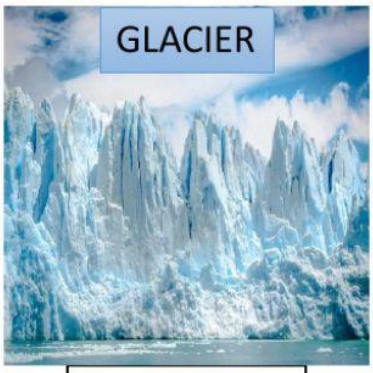

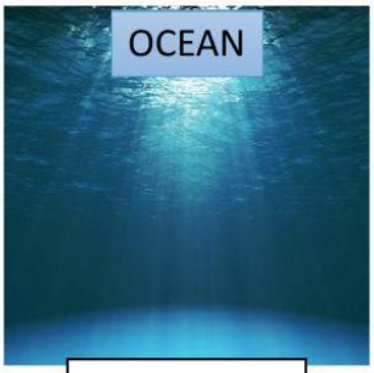

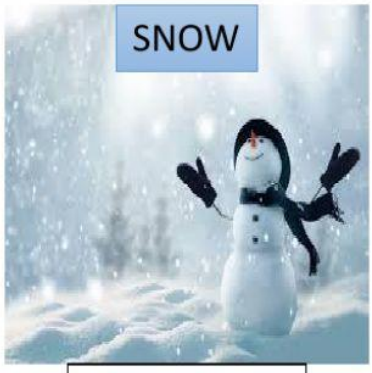

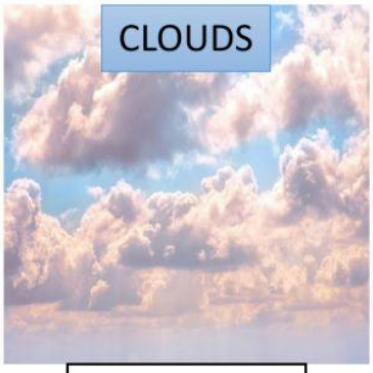

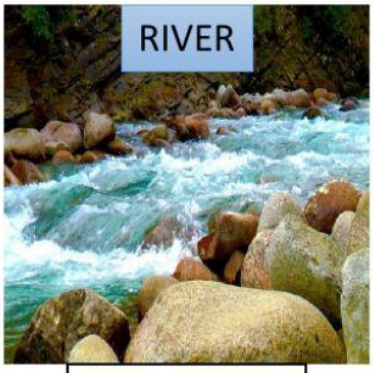

Write an "S" next to wáter as **solid**, an "L" next to wáter as a **liquid** and a "G" next to water as a **gas**.

2. Complete the question

In nature, wáter can be found in three states

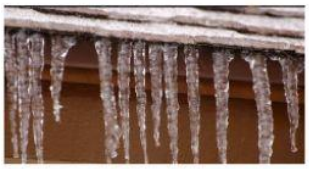

_____

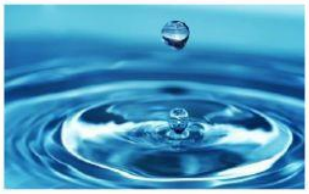

_____

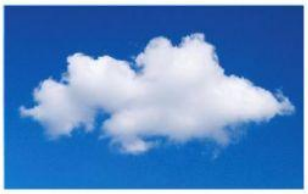

_____