THE PUPIL
SAVEETHA ECO SCHOOL

NUMERACY WORKSHEET- (2020- 2021)

Name : _____ **Std :UKG**

Focus: Greater than , Less than.

I. Compare the numbers and tick the correct symbols.

1. 3 > < 2

2. 8 > < 9

3. 1 > < 5

4. 2 > < 4

5. 4 > < 6

6. 9 > < 7

7. 3 > < 2

8. 8 > < 10