Name: _____

Number Bonds

Finish the number bonds and complete the number sentences.

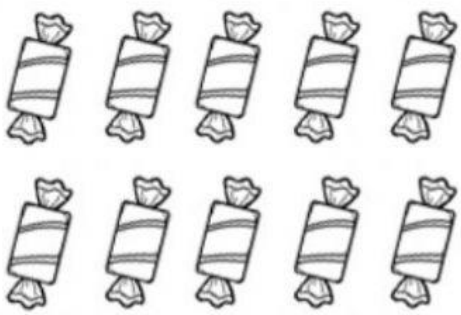

10 — 3 — ___

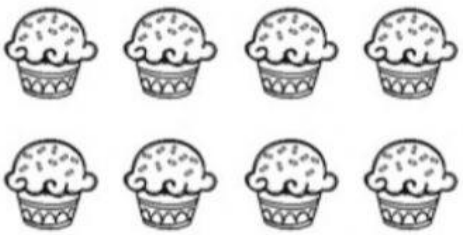

10 − 3 = ☐

8 — 4 — ___

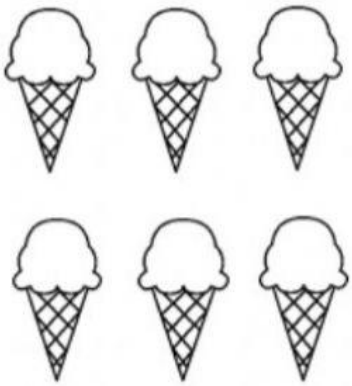

8 − 4 = ☐

6 — 2 — ___

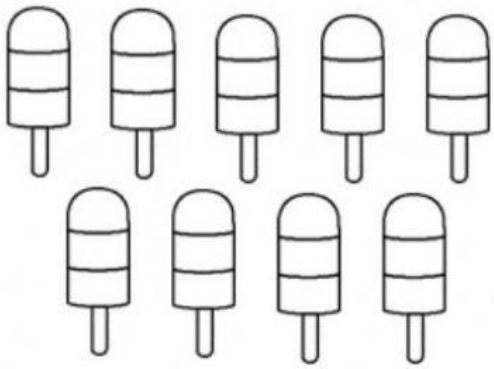

6 − 2 = ☐

9 — 5 — ___

9 − 5 = ☐