Name _____Date _____

Survey your classmates, then complete the graph below.

Number of Students

eight 8					
seven 7					
six 6					
five 5					
four 4					
three 3					
two 2					
one 1					
	FIVE GUYS FAMOUS BURGERS and FRIES	Chick-fil-A	McDonald's	BURGER KING	TACO BELL

Name of Restaurant