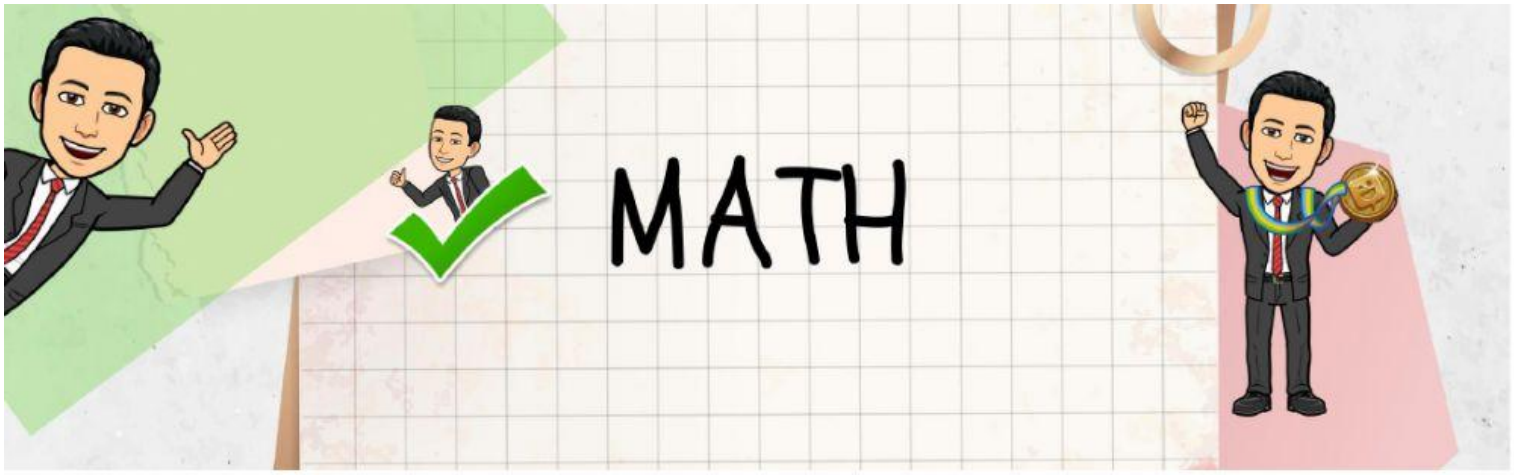

POLYGONS	# OF SIDES	# OF VERTICES
	3	
		4
		6
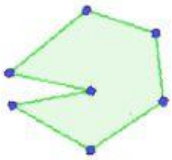	7	
		10

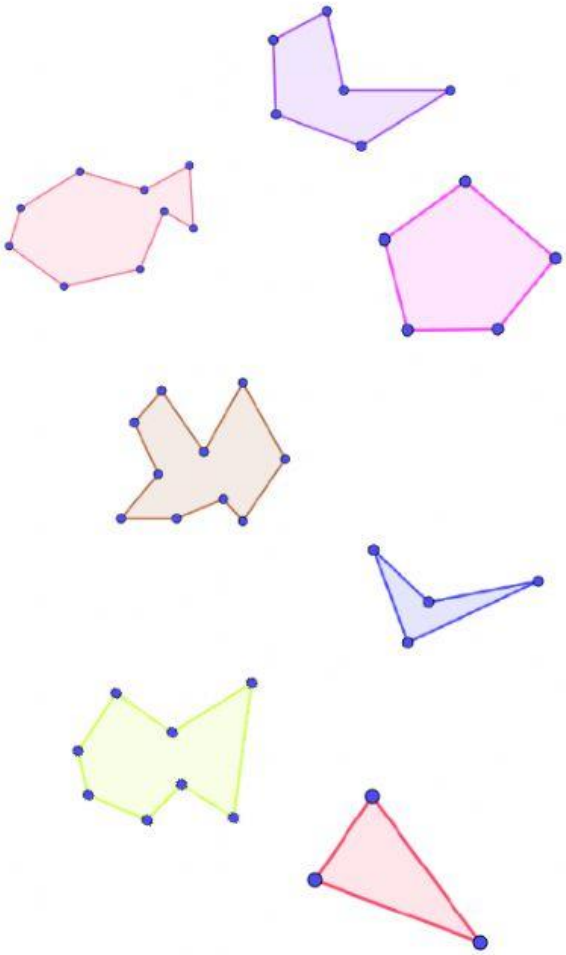

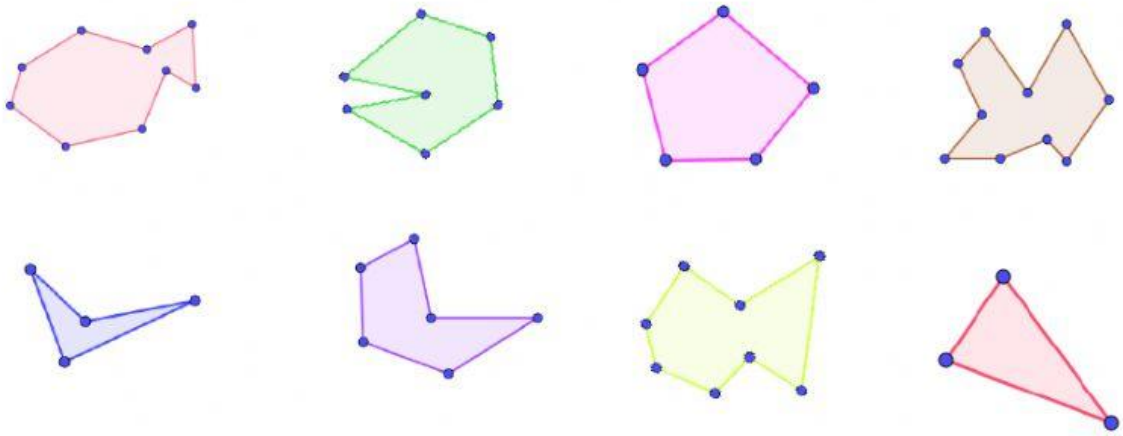

ANSWER THE FOLLOWING QUESTIONS:

1. HOW MANY POLYGONS ARE THERE? _____

2. WHAT COLOR IS THE TRIANGLE? _____

DRAG AND DROP THE POLYGONS:

A POLYGON WITH 5 SIDES	A POLYGON WITH 6 VERTICES	A POLYGON WITH 9 SIDES	A POLYGON WITH 8 VERTICES