Name_____

Date _____

Write the numeral represented by the Base Ten Blocks.

Base Ten Blocks	Numeral
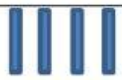	_____
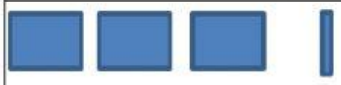	_____
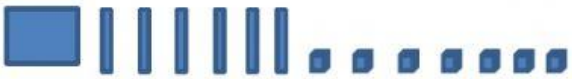	_____
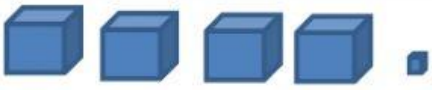	_____
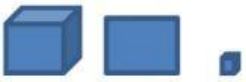	_____
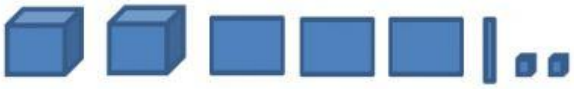	_____

Remember their worth!

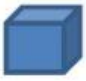 **= 1000**

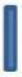 **= 10**

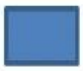 **= 100**

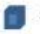 **= 1**