Interpreting Data from a Tally Graph

Complete the graph. Use the data from the graph to answer the questions.

Our Favorite Sport

Sport	Tally Marks	#
football	𝍸 𝍸 |	
basketball	𝍸 𝍸 𝍸 |||	
soccer	𝍸 𝍸 ||	

1. How many people like football? _____
2. How many people like basketball? _____
3. How many people like soccer? _____
4. Which had the most? _____
5. Which had the least? _____
6. How many more like basketball than soccer? _____