MATHEMATICS

Tens and Ones

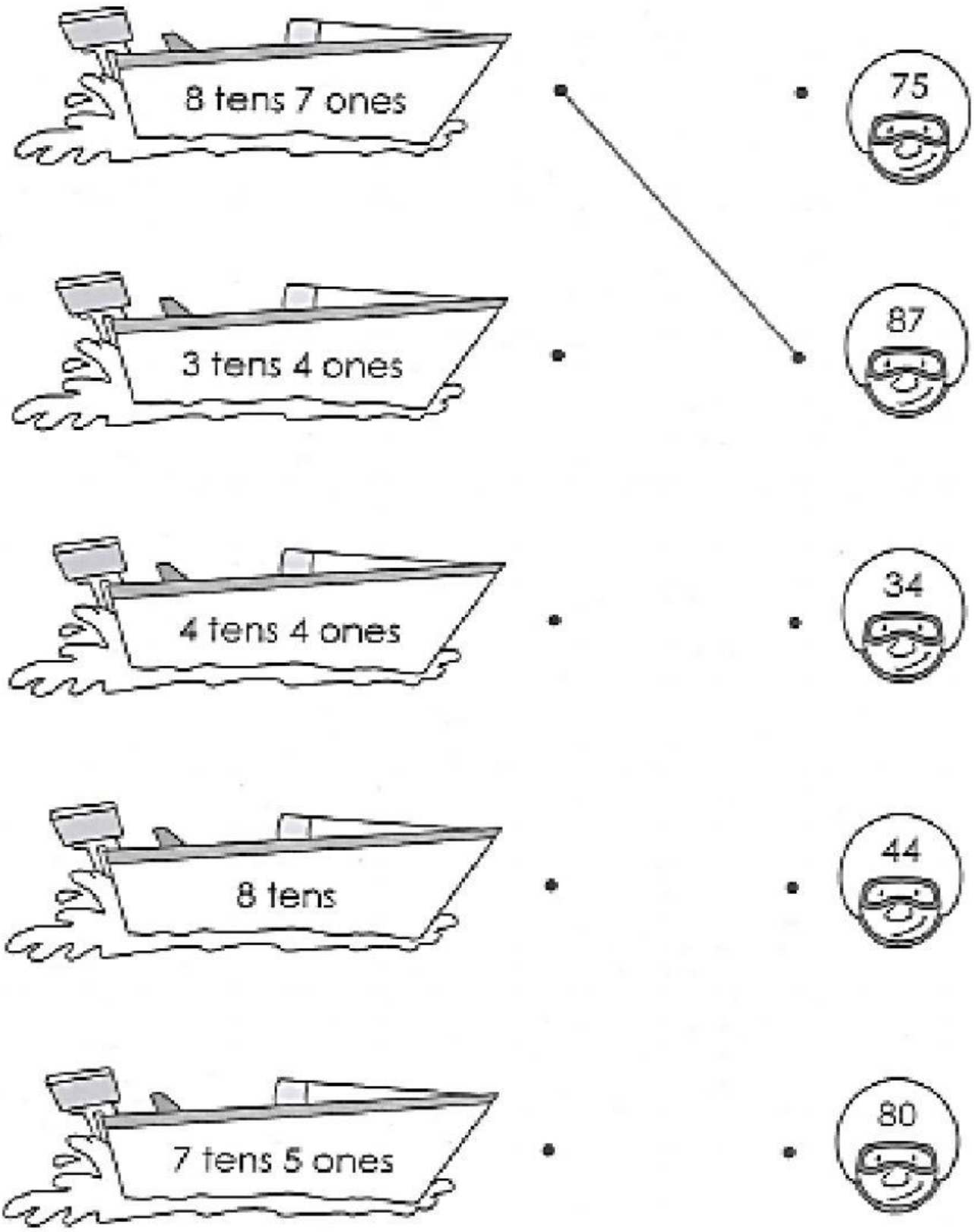

Match the numbers together.

MATHEMATICS

How many tens and ones are there?
Fill in the missing numbers.

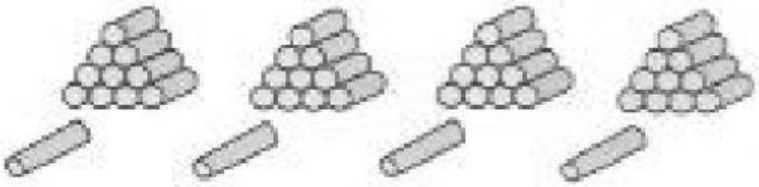

Example

4 tens 4 ones

44

a)

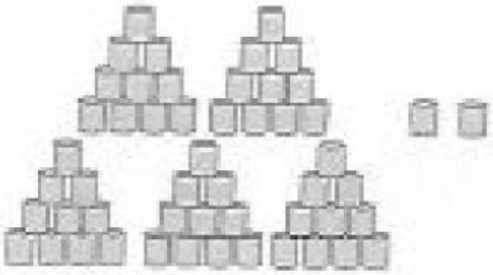

_____ tens _____ ones

b)

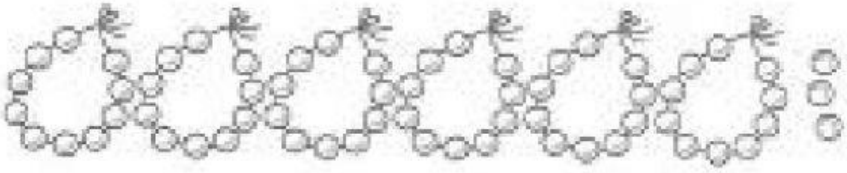

_____ tens _____ ones

c)

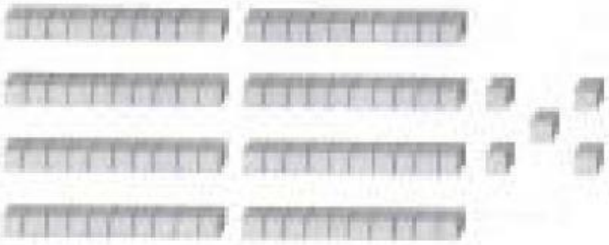

_____ tens _____ ones

MATHEMATICS

Count the tens and ones.
Then, type the missing numbers.

a)

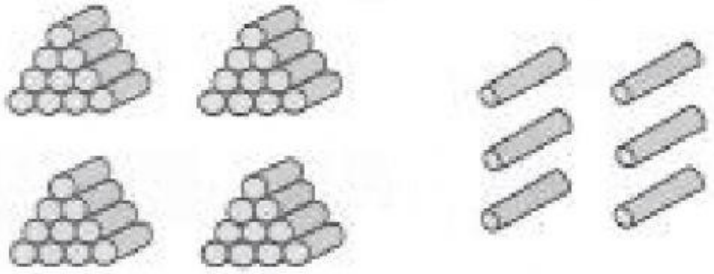

Tens	Ones

b)

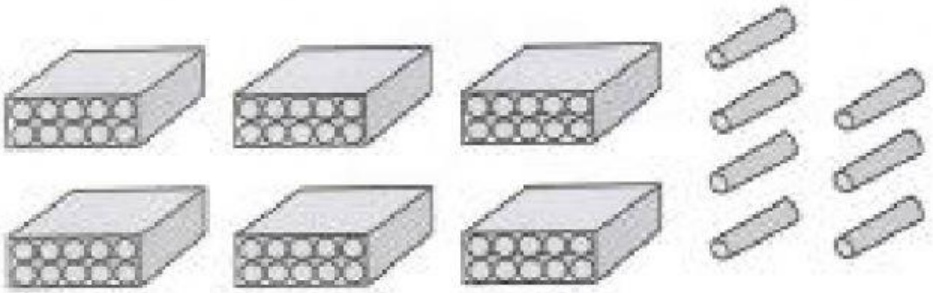

Tens	Ones

c)

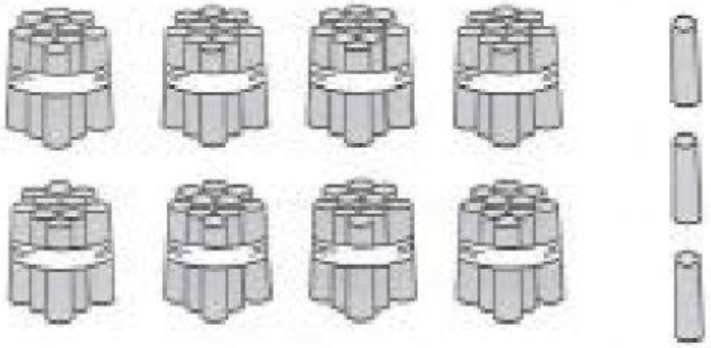

Tens	Ones