D.A.V.PUBLIC SCHOOL, PASCHIM ENCLAVE

Class -1, Maths

Q1.

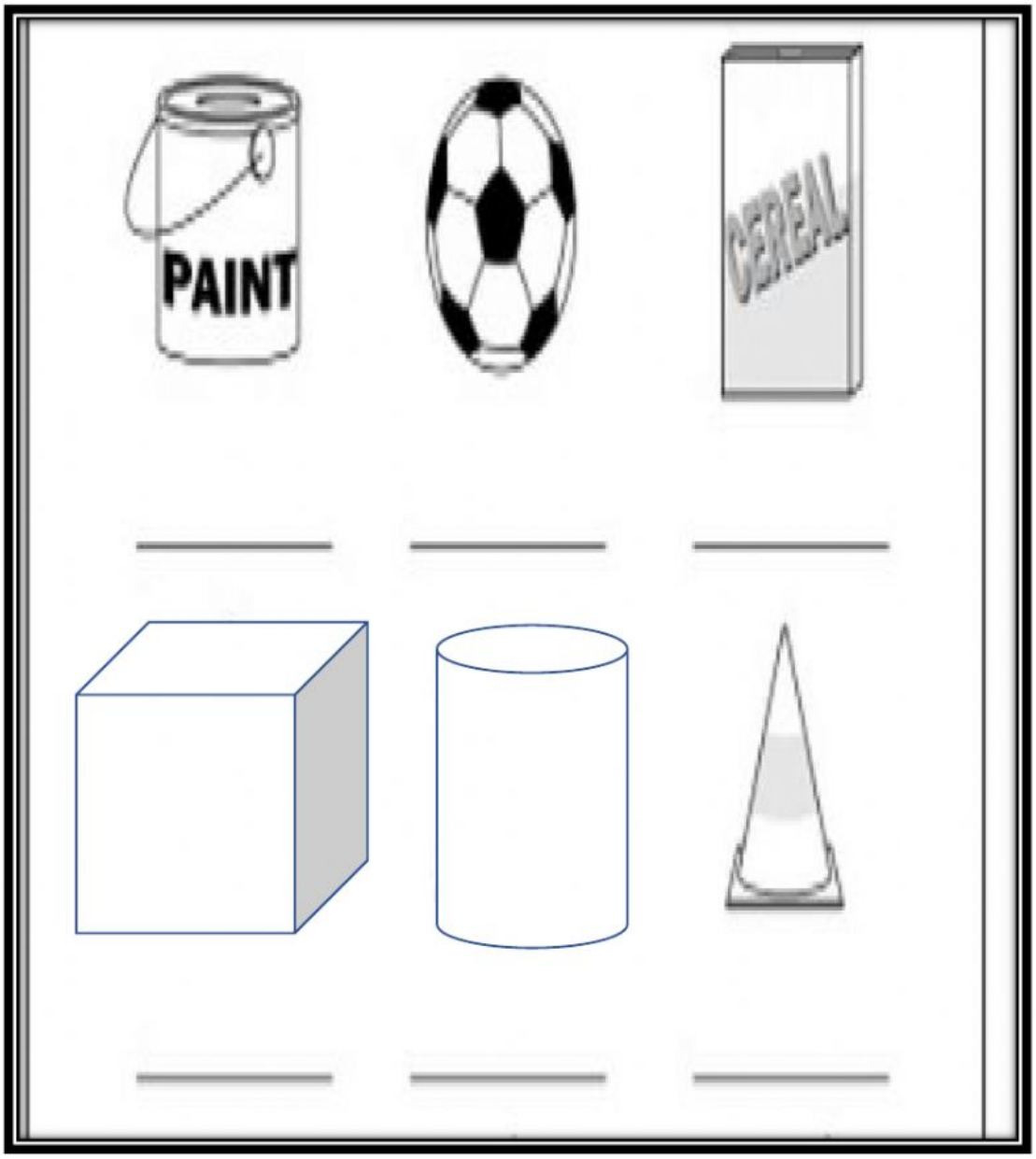

Name the shapes and write its faces