GRACE VALLEY INDIAN SCHOOL
KG2 NUMERACY TASK SHEET

DATE:

TOPICS COVERED: NUMBERS 1-30

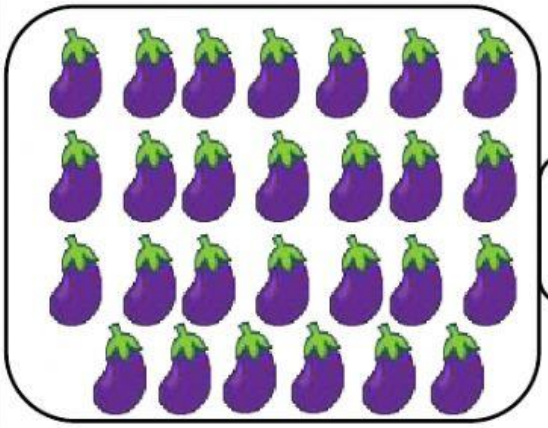

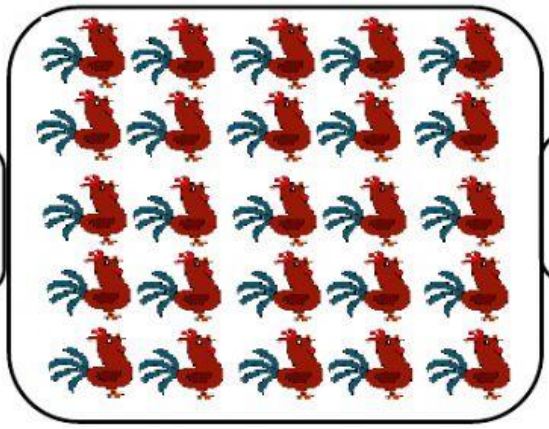

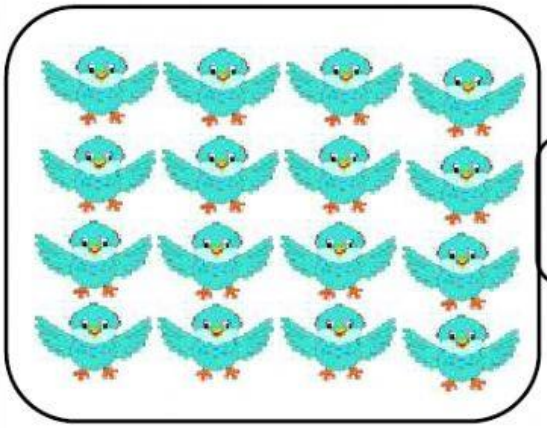

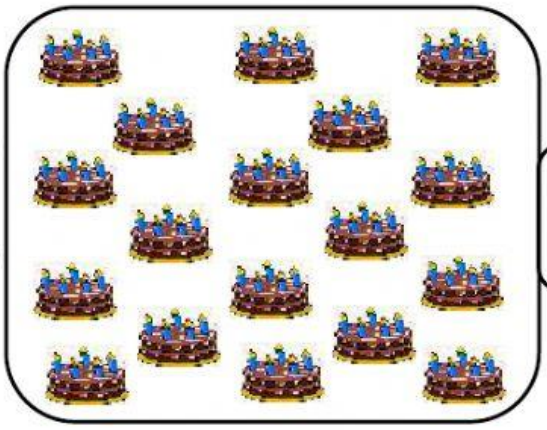

Count the pictures,Drag and match the correct answer.

16	27	18	25

Kindly take the snap of the completed work and upload it in the google classroom.