COMPUTER 1
Quarter 1-Week 4

WORKSHEET

NAME: _____

SECTION: _____ DATE: _____

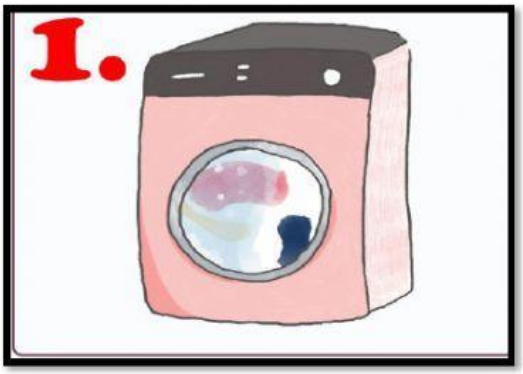

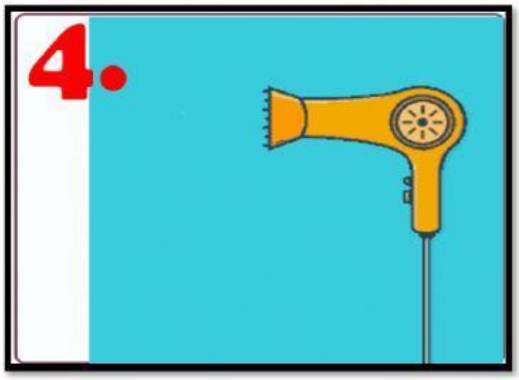

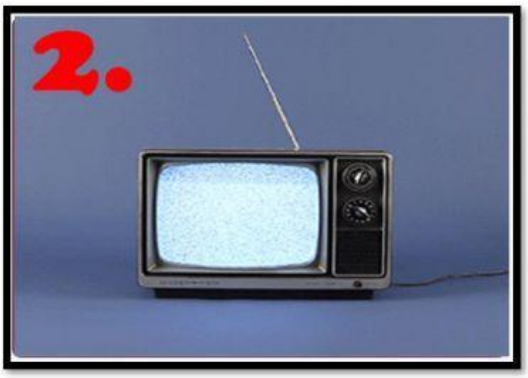

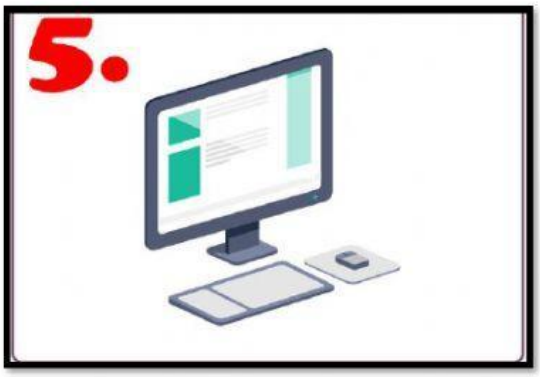

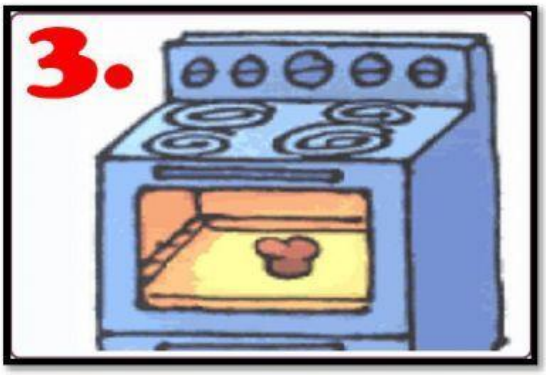

A. Identify the following machines at home. Explain it's uses or functions.

B. The following pictures are examples of home appliances. Match the words with its pictures.

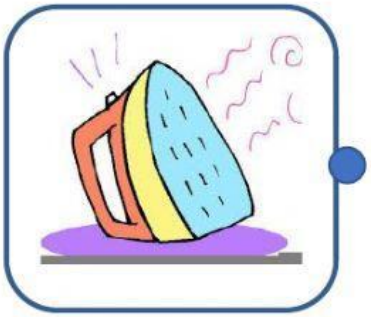

Refrigerator

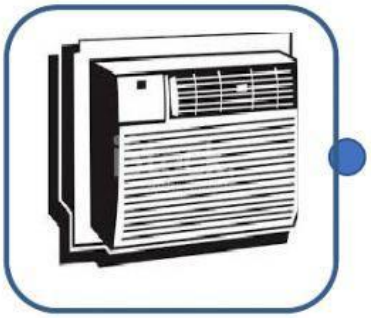

Oven toaster

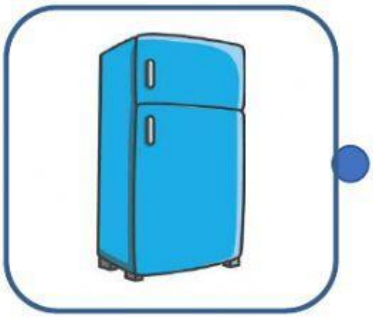

Flat iron

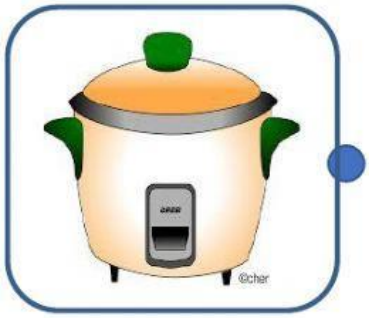

Air condition

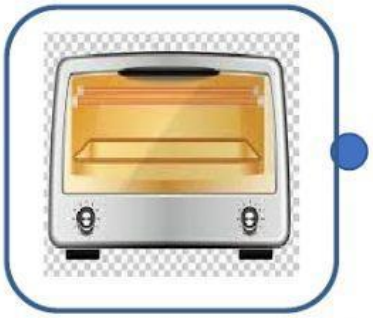

Rice cooker