Maths Live Worksheet
Grade 6
Three dimensional shapes.

Match the following...

A	B
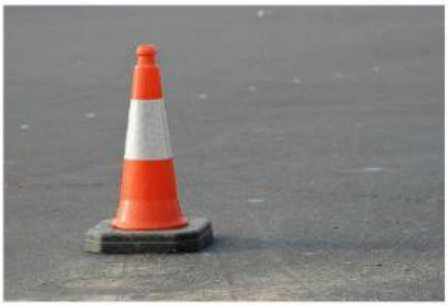	Cylinders
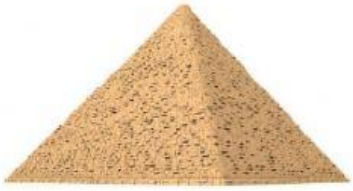	Cone
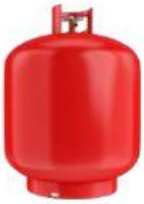	Cubes
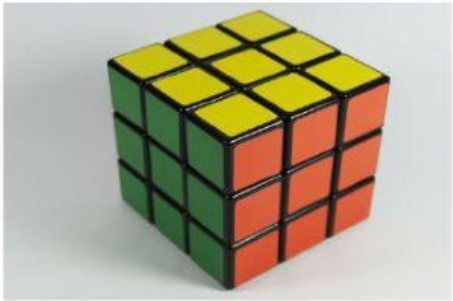	Pyramids