Let us learn subtraction

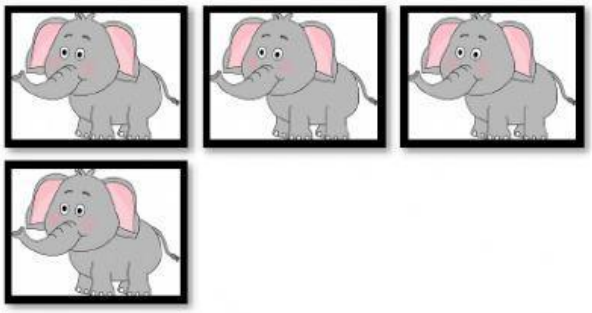

* With the help of the picture solve subtraction: (Drag and drop your answer)

4 - 2 = ☐

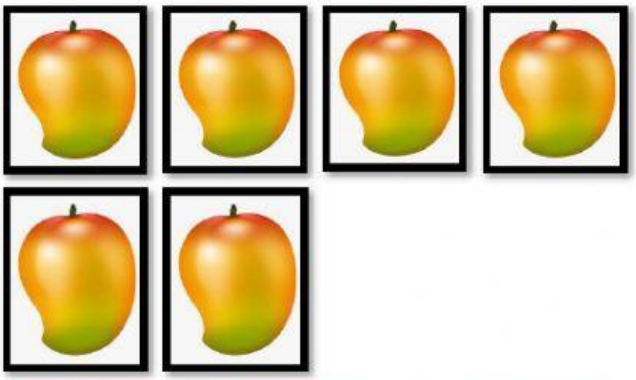

6 - 3 = ☐

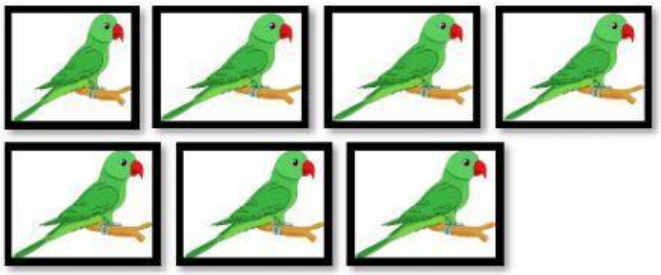

7 - 1 = ☐

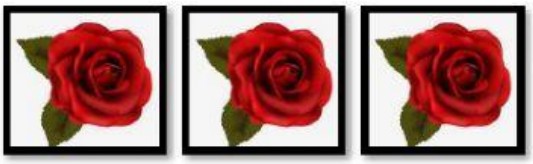

3 - 2 = ☐

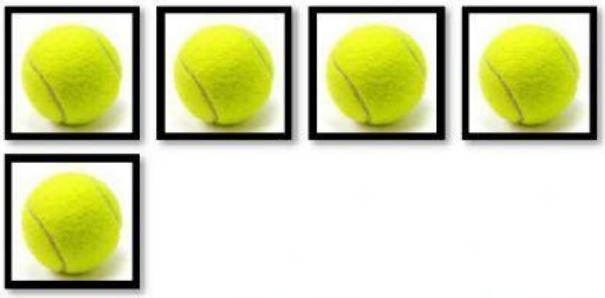

5 - 1 = ☐

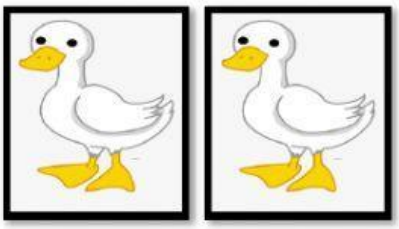

2 - 2 = ☐

1 6 4 0 2 3