MATHEMATICS

Watch this video first.

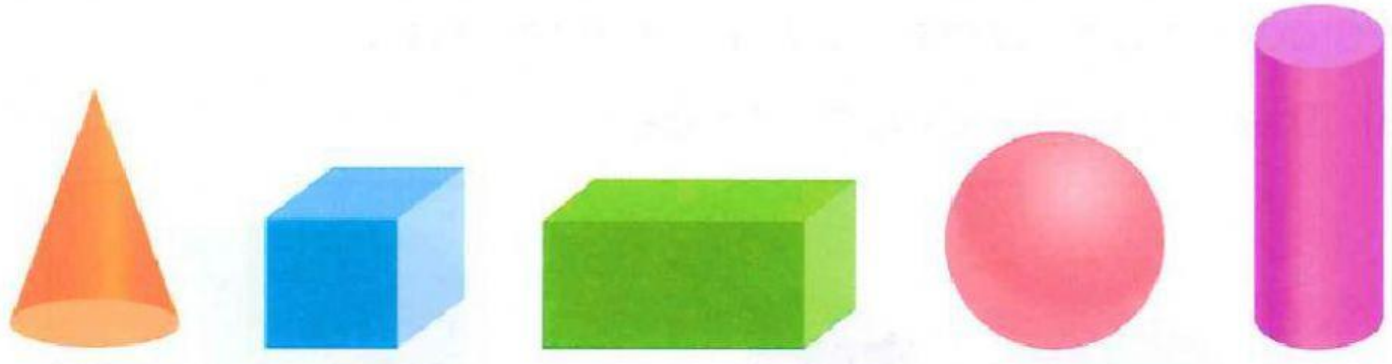

Match each solid shape to it's name.

sphere cube cylinder cone cuboid

MATHEMATICS

Select the solid shape that matches the object.

Object	Solid shapes
a) 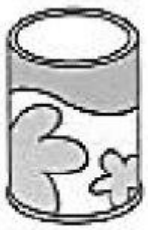	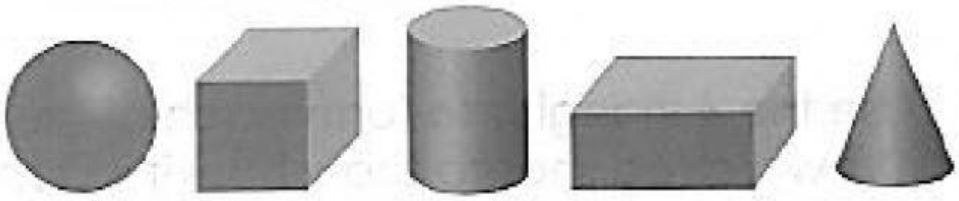
b) 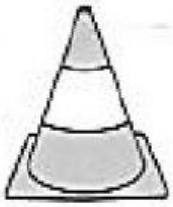	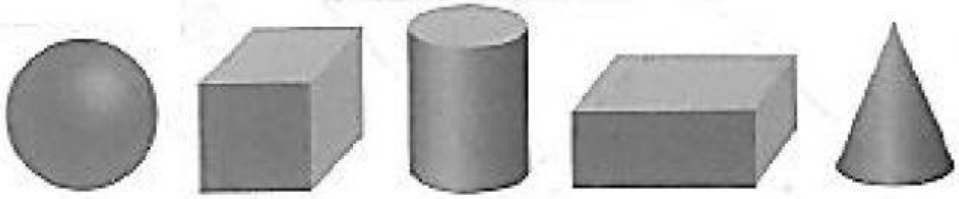
c) 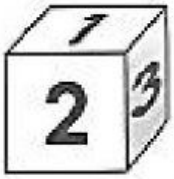	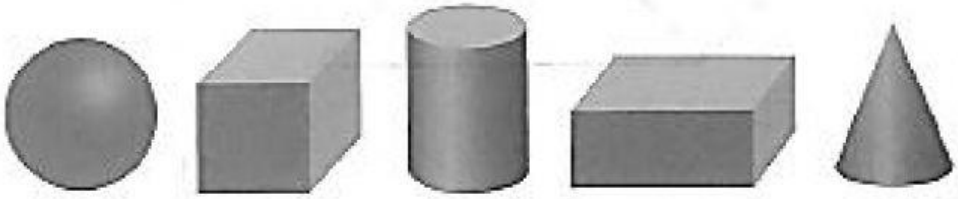
d) 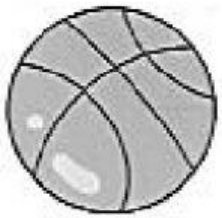	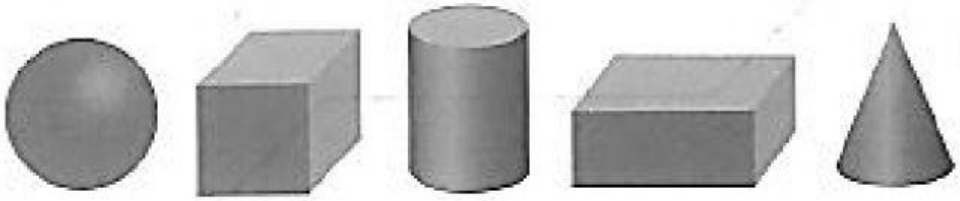
e) 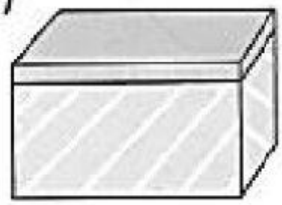	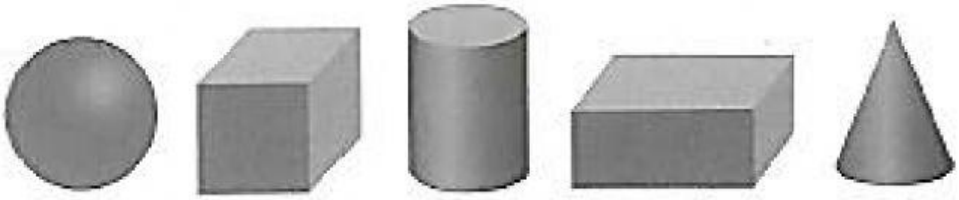

MATHEMATICS

Match the object to the correct solid shape.

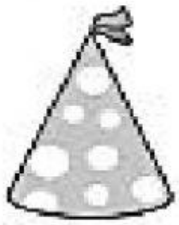

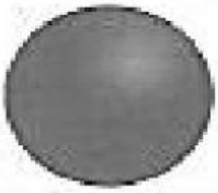

sphere

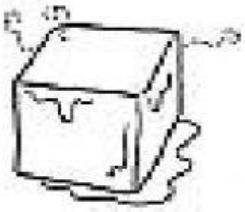

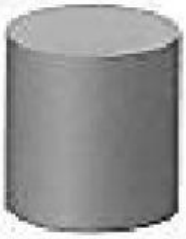

cylinder

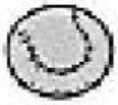

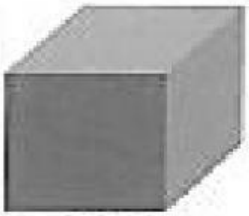

cube

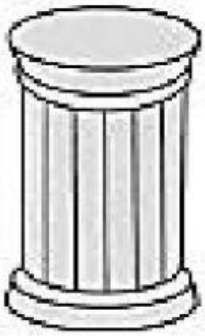

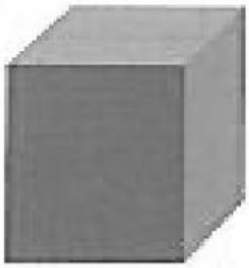

cuboid

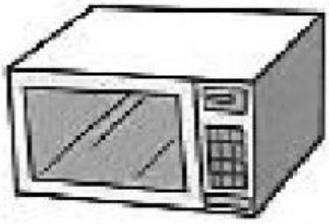

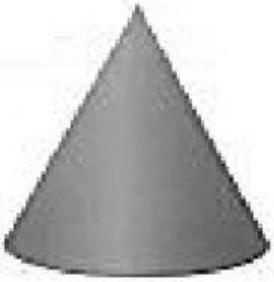

cone