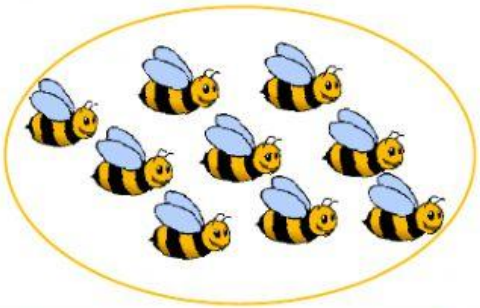

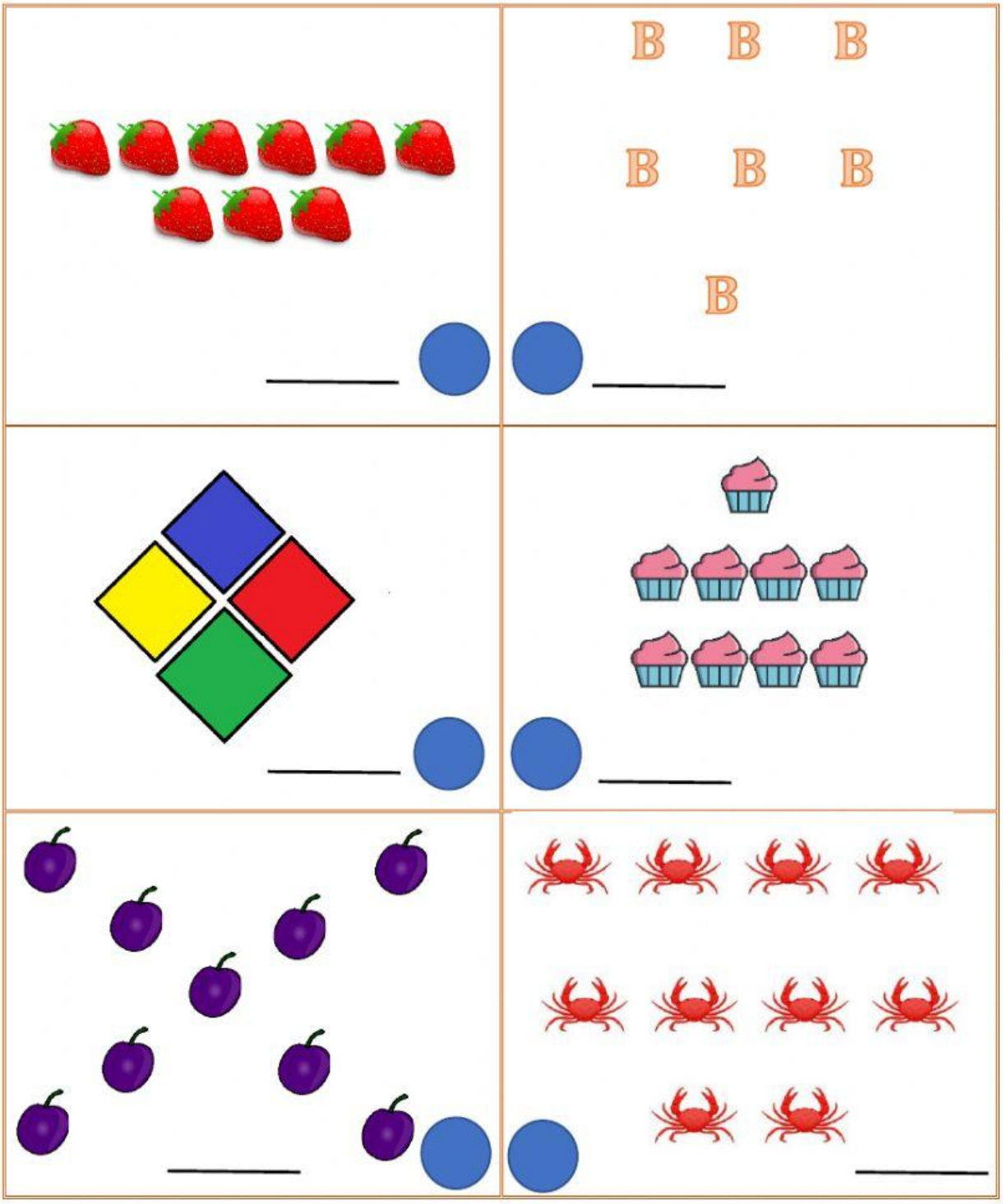

Count and choose set of nine 9