Using fractions as numbers

Complete the number lines by filling in the empty spaces.

1.

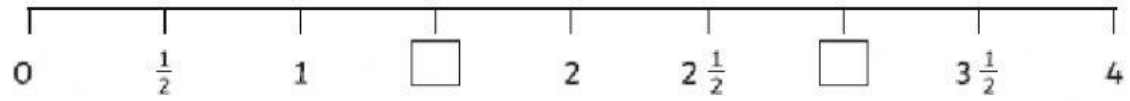

2.

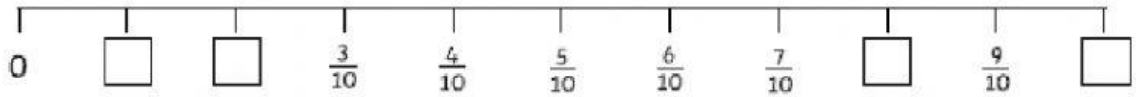

3.

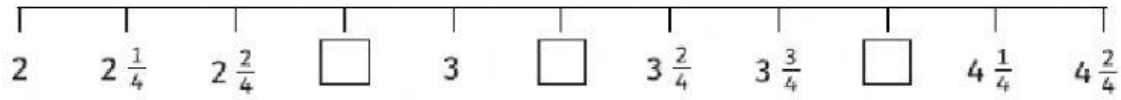

4.

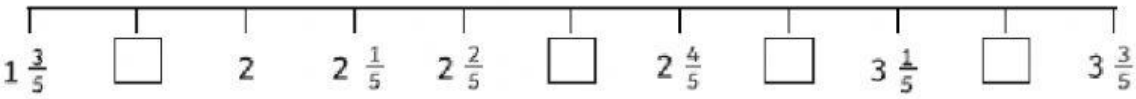

What are the missing numbers in each of the number lines? Fill in the empty boxes. Count along each number line to help you.

5.

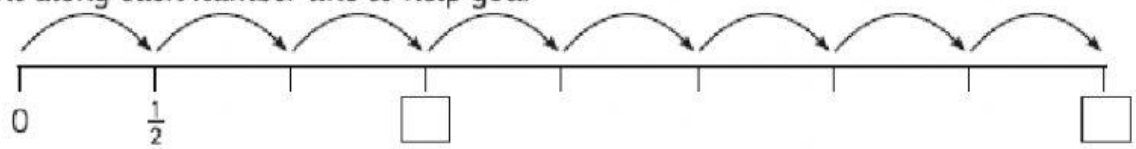

6.

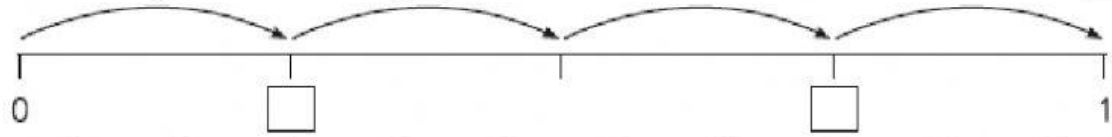

7.

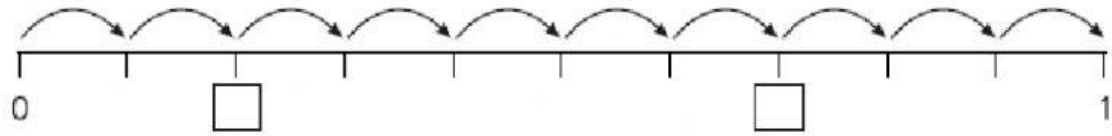