UNIT 1: Whole Numbers 1
Lessons: 6, 7, 8

Name: _____ **Date:** _____

Q1.

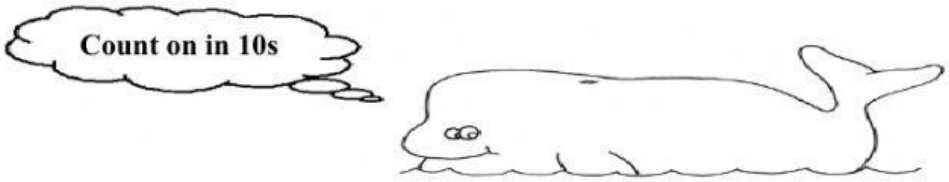

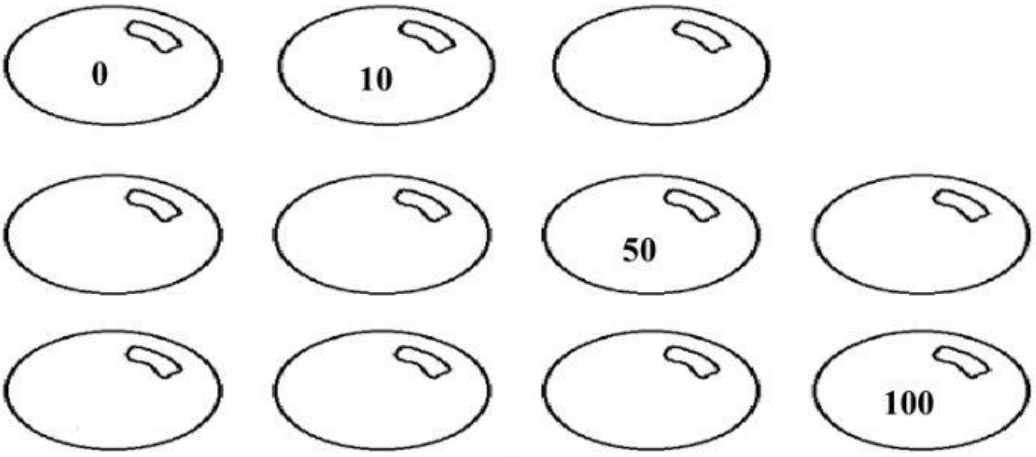

Count on in 10s. Fill in the missing numbers.

Q2.

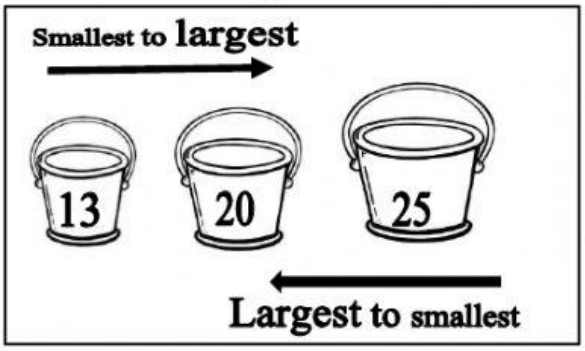

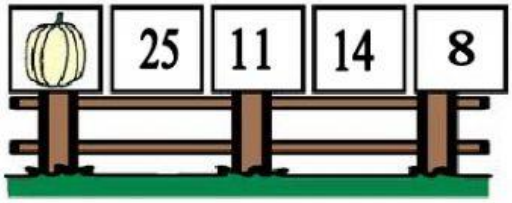

(a) Order the numbers from largest to smallest.

(b)

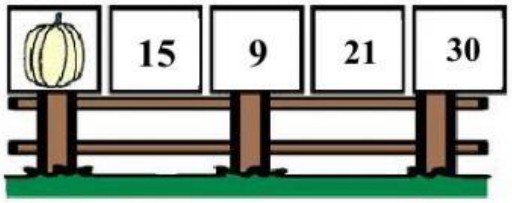

Order the numbers from smallest to largest.

Q3. Estimate how many objects are there and check this by counting.

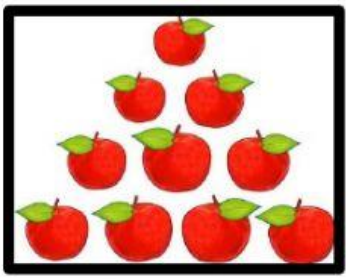

Estimate: _____ Count: _____

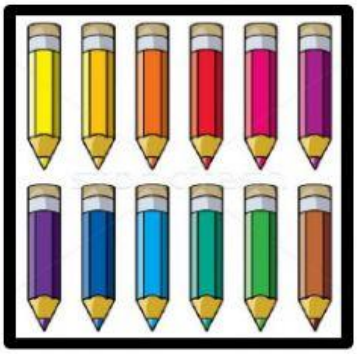

Estimate: _____ Count: _____

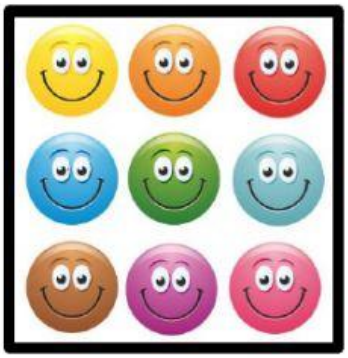

Estimate: _____ Count: _____