Identify the 3D shapes.

Shape	Name
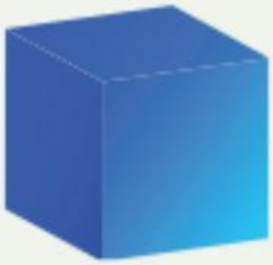	Cylinder
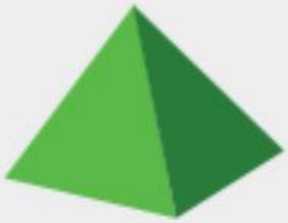	Pyramid
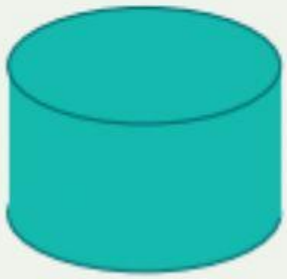	Cube
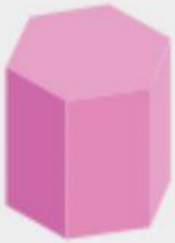	Rectangular prism
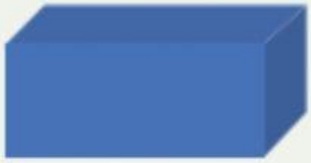	Hexagonal prism