NEXT DOLLAR UP!

ITEM	PRICE	NEXT DOLLAR UP
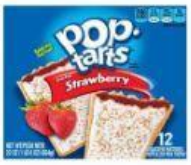	$3.15	$_____
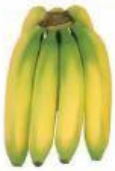	$1.39	$_____
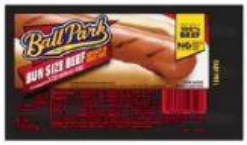	$5.69	$_____
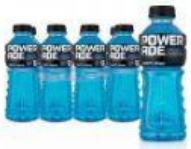	$4.75	$_____
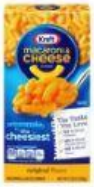	$1.15	$_____

What would be your <u>total</u> if you wanted to buy all 5 items? $_____	What would be the <u>next dollar up</u>? $_____