STATES OF MATTER

1. Is it a **SOLID** 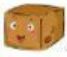 , a **LIQUID** 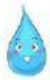 or **GAS** 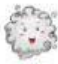 ? Write next to each picture.

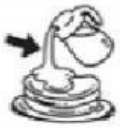 _____ 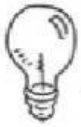 _____ 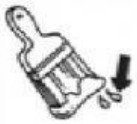 _____

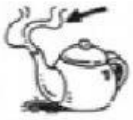 _____ 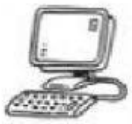 _____ 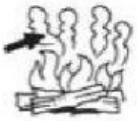 _____

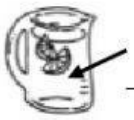 _____ 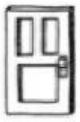 _____ 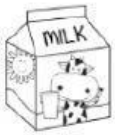

_____

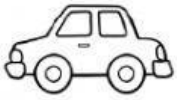 _____ 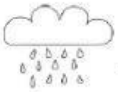 _____ 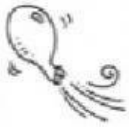 _____

2. Match.

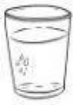

a. Water is a...

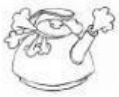

b. Water vapour is a...

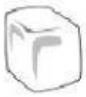

c. Ice is a...

solid.

liquid.

gas.

3.

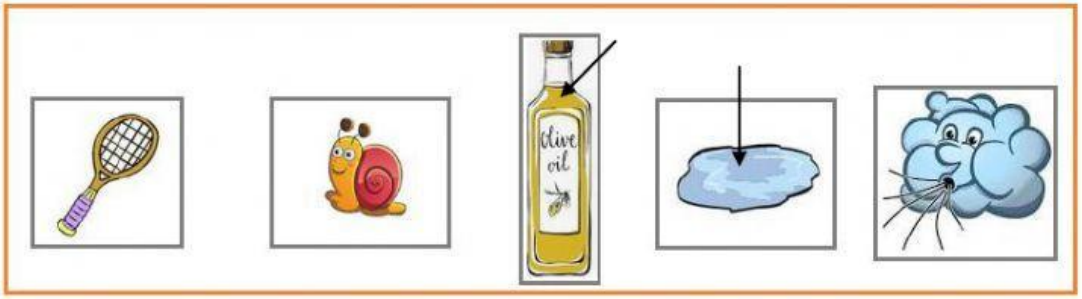

Click on the items that are **LIQUIDS**.

4.

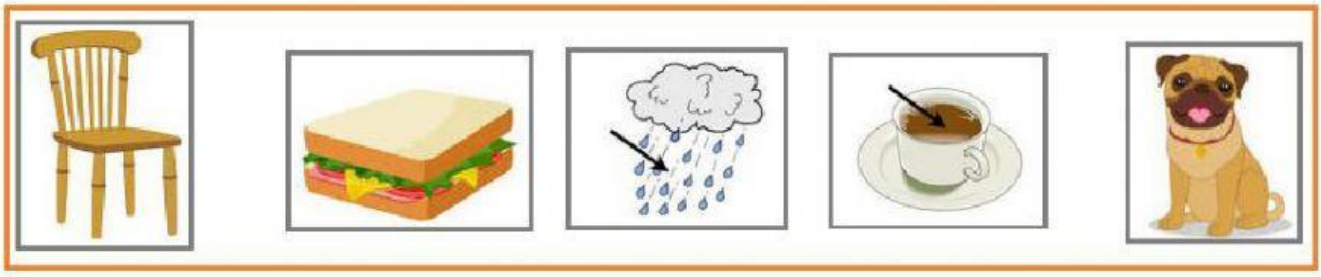

Click on the items that are **SOLIDS**.

5.

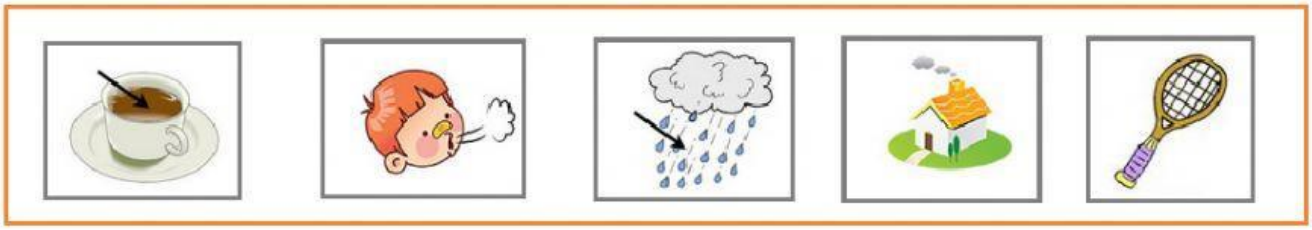

Click on the items that are **GASES**.