Name _____

Types of Fractions

Model	Improper Fraction	Mixed Number
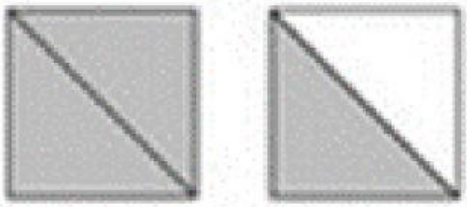	$\frac{3}{2}$	1 ½
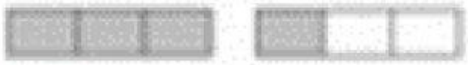	_____	_____
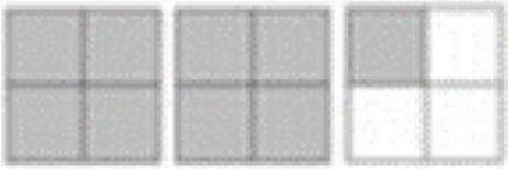	_____	_____
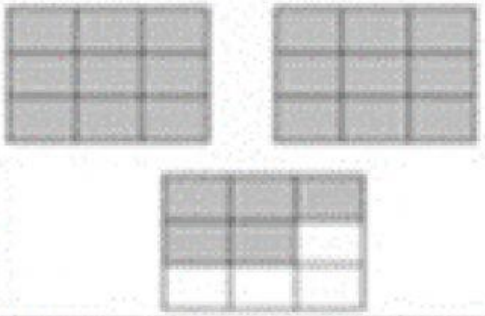	_____	_____