Shapes and Patterns Practice Liveworksheet

I. Click on what comes next! (10 points)

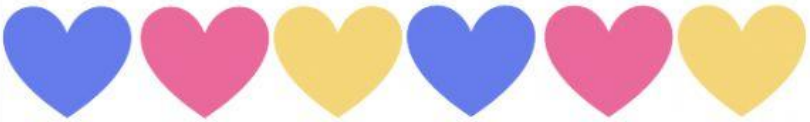	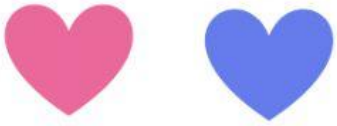
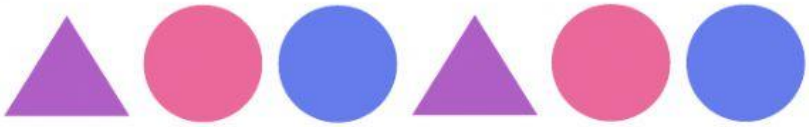	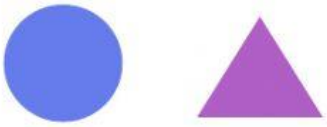
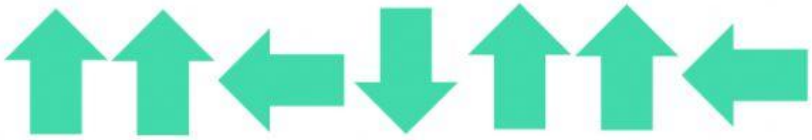	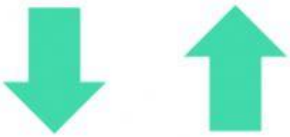
D, D, E, E, D, D, E, E, D, D, E,	E D
1, 3, 5, 7, 1, 3, 5, 7, 1, 3, 5, 7,	5 1

II. Type up the name of the shape or solid shown in the picture. Then, tell whether it is a shape or a solid. Look at the list of shapes or solids in the box below for help. (20 points)

square	cylinder	rectangular box	pyramid	cone
circle	triangle	rectangle	sphere	cube

Picture	Name of Shape or Solid	Is it a shape or a solid?
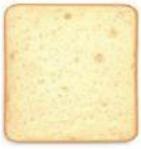		
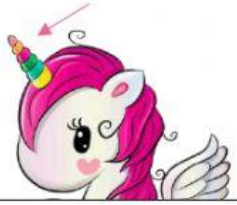		
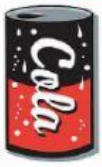		

LIVEWORKSHEETS

Picture	Name of Shape or Solid	Is it a shape or a solid?
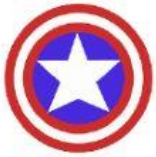		
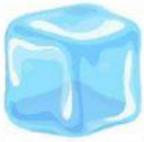		
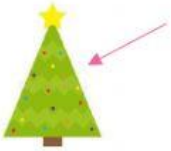		
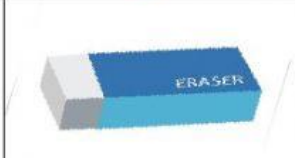		
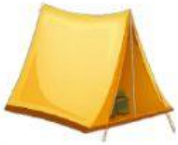		
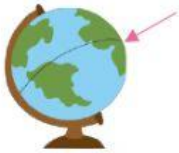		
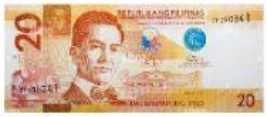		

You're done! Pass your worksheet to get your results. If you are not happy with them, retake this liveworksheet. Only attach a screenshot of your highest score. Please go back to the Google Slides for more practice too.

LIVEWORKSHEETS