Name : **Class :**

Name the circuit below correctly, series circuit (1) or parallel circuit. (2)

1.	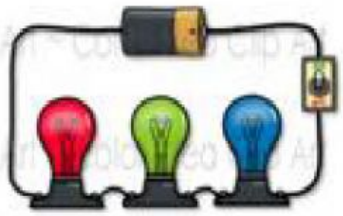	2.	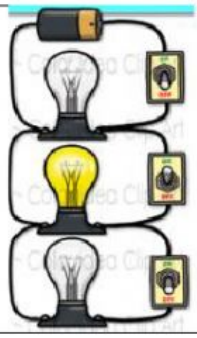
3.	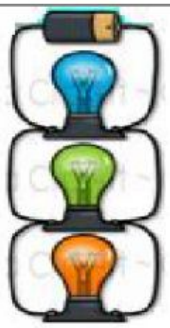	4.	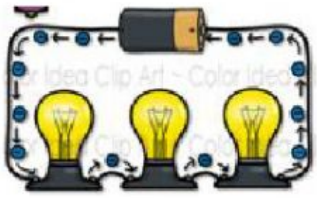
5.	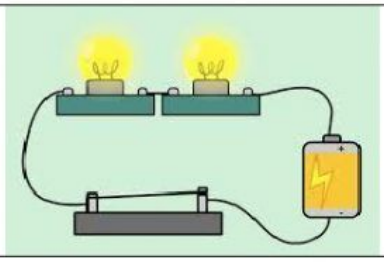	6.	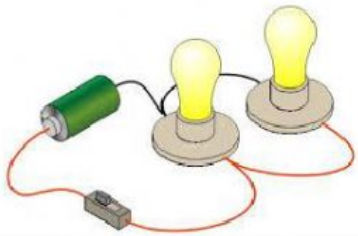
7.	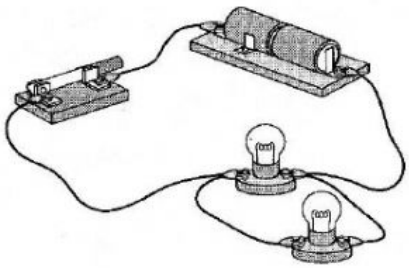	8.	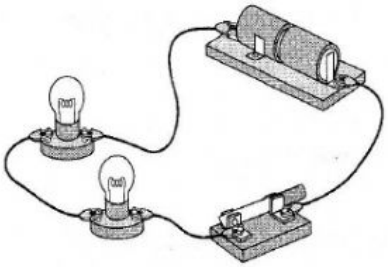

LIVEWORKSHEETS
LIVEWORKSHEETS