Which one of the two objects in the box do you think would be **heavier**? Click on it.

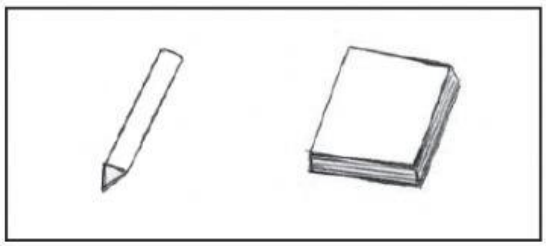

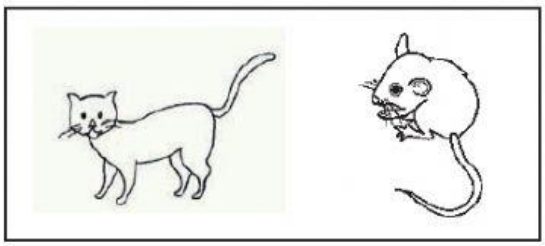

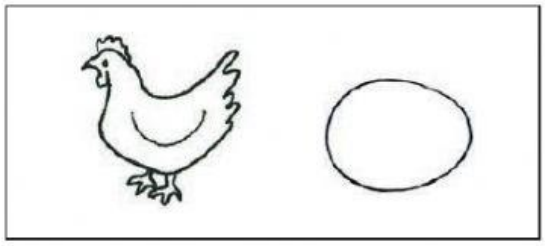

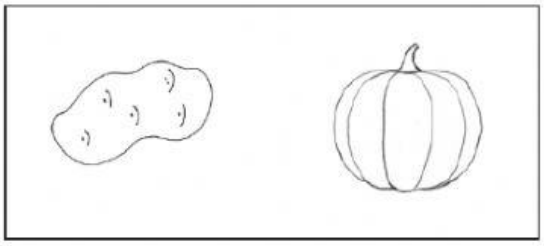

Which one of the two objects in the box do you think would be **lighter**? Click on it.

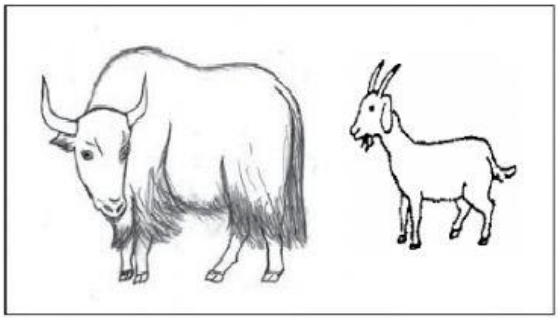

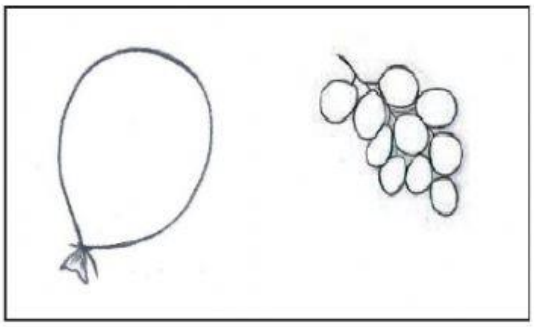

LIVEWORKSHEETS