What time is it?

Drag the written time under the correct clock.

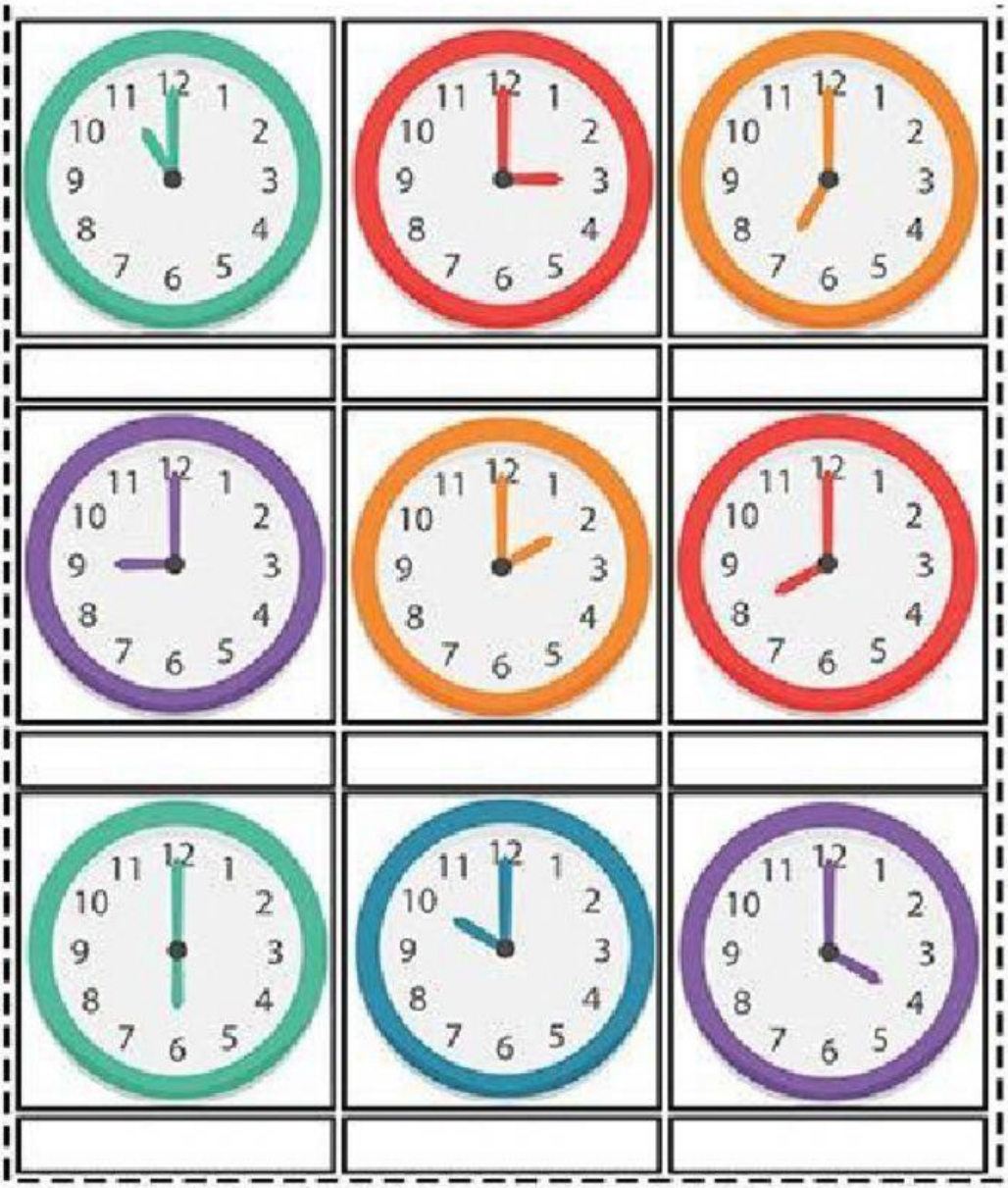

It's six o'clock.	It's eleven o'clock.	It's three o'clock.
It's eight o'clock.	It's two o'clock.	It's nine o'clock.
It's four o'clock.	It's seven o'clock.	It's ten o'clock.

LIVEWORKSHEETS