Αριστερά – Δεξιά

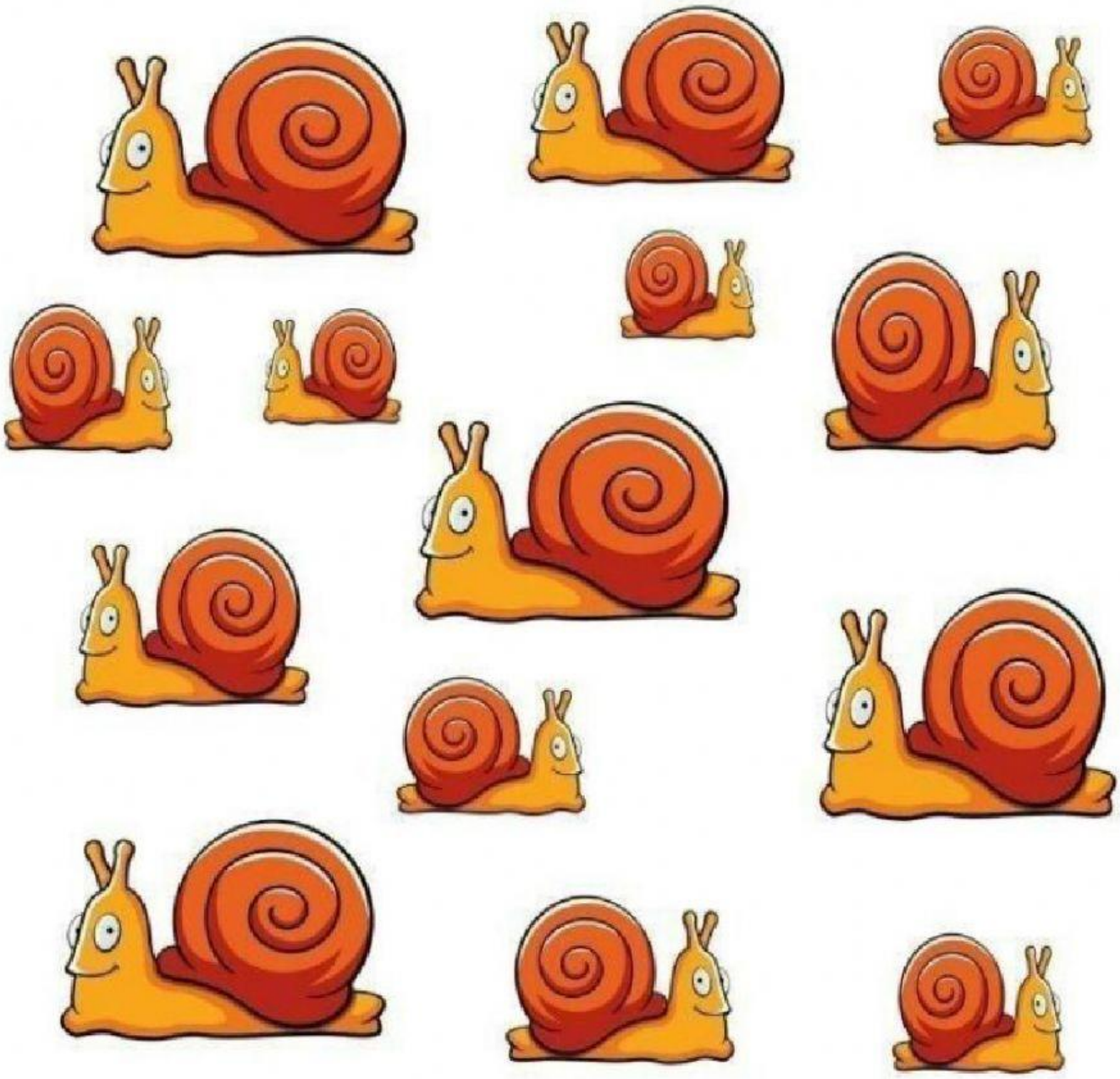

Βρες αυτά που κοιτάζουν προς τα δεξιά.

LIVEWORKSHEETS

Αριστερά – Δεξιά

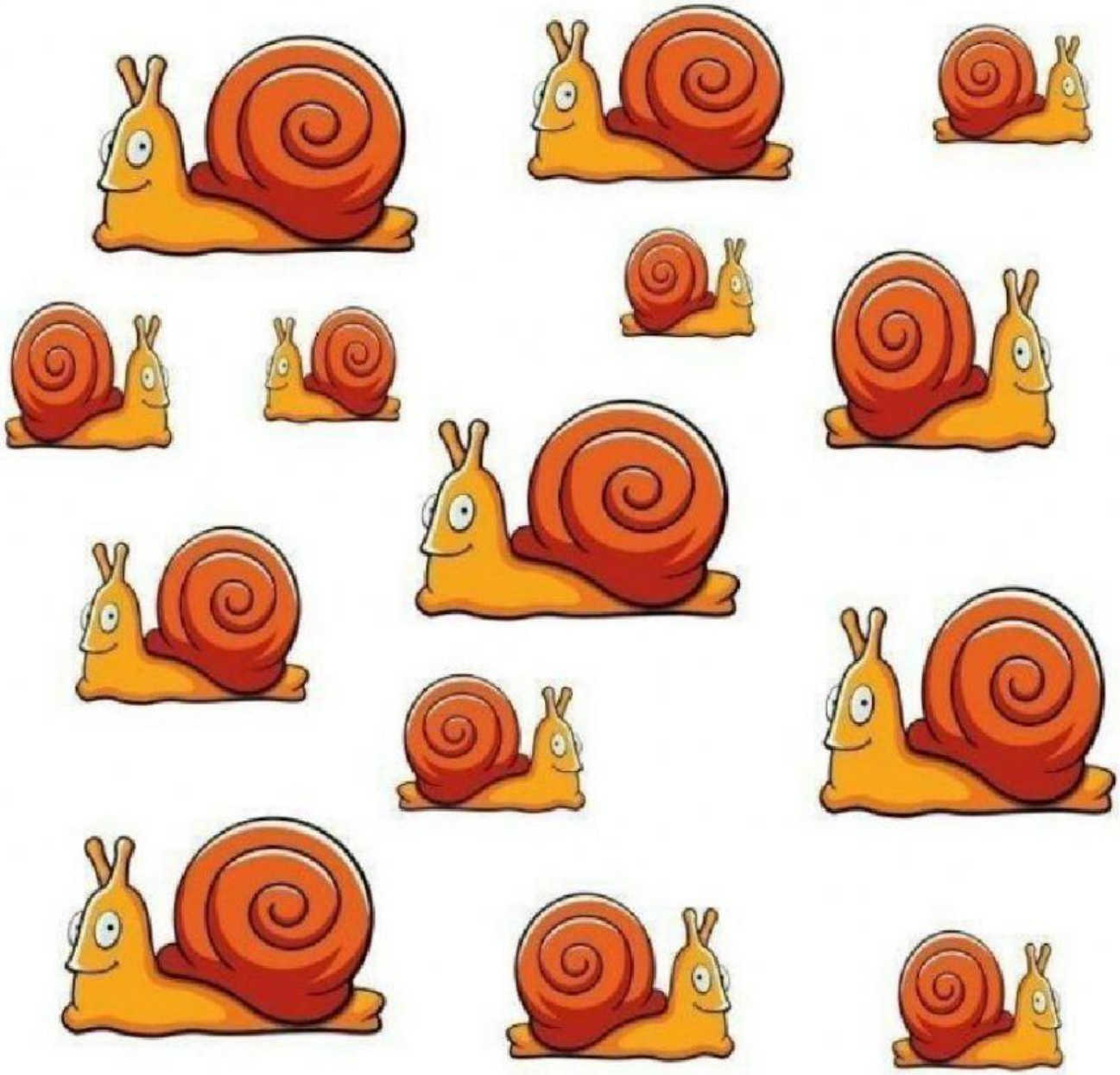

Βρες αυτά που κοιτάζουν προς τα αριστερά.

LIVEWORKSHEETS