Circle the Correct Time

The clocks are all showing different times. Which time listed below is correct?
Circle the correct answer.

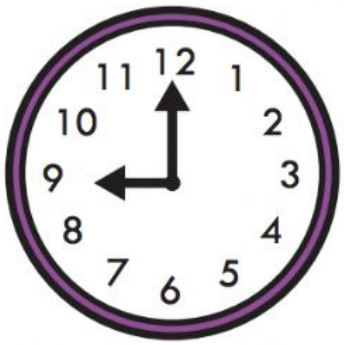

11:00 9:00

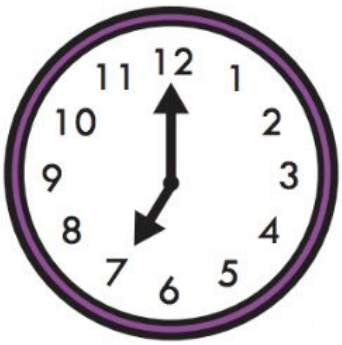

2:00 7:00

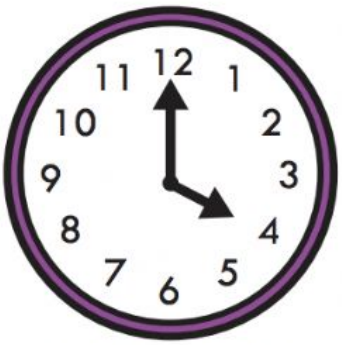

8:00 4:00

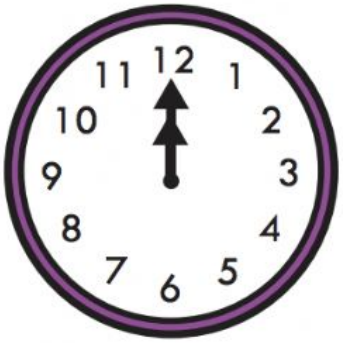

12:00 1:00

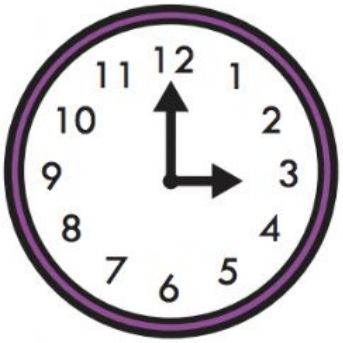

4:00 3:00

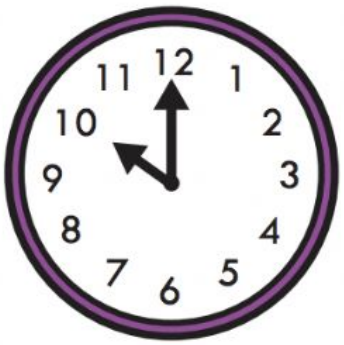

10:00 8:00

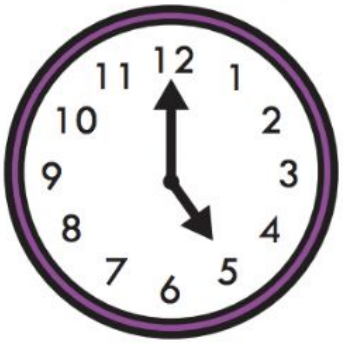

4:00 5:00

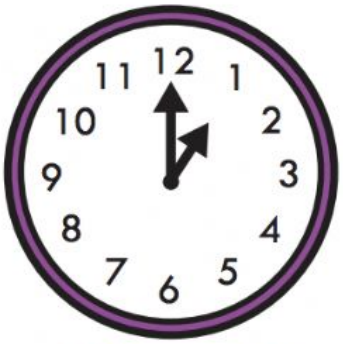

1:00 11:00

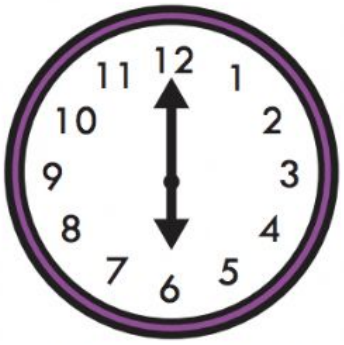

6:00 12:00

education.com Copyright © 2013-2014 by Education.com

More worksheets at www.education.com/worksheets