VISUALIZING NUMBERS 1-50

Direction: Write the letter of your answer on the blank.

____ 1.

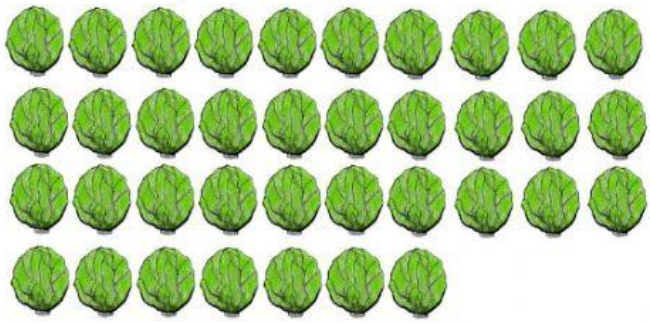

How many cabbages are there?

a. 27 b. 37 c. 47

____ 2.

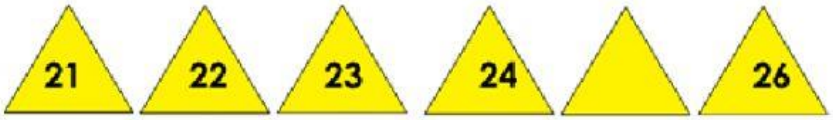

What is the missing number?

a. 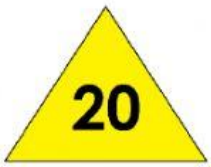

b. 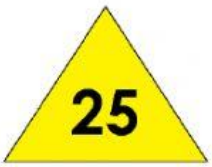

c. 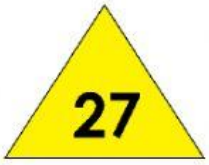

____ 3. Which set has 12 objects?

a. 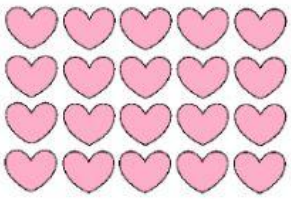

b. 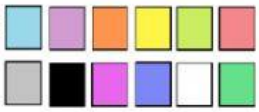

c. 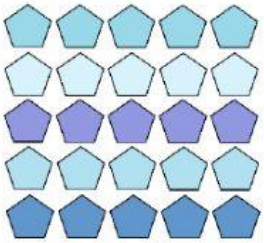

____ 4. Which set has 19 objects?

a. 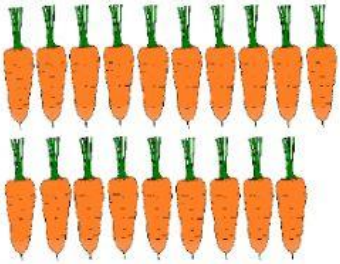

b. 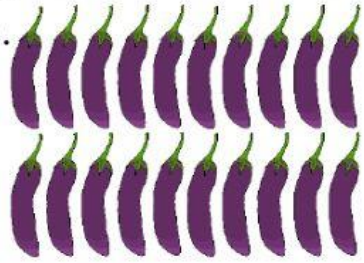

LIVEWORKSHEETS

____ 5.

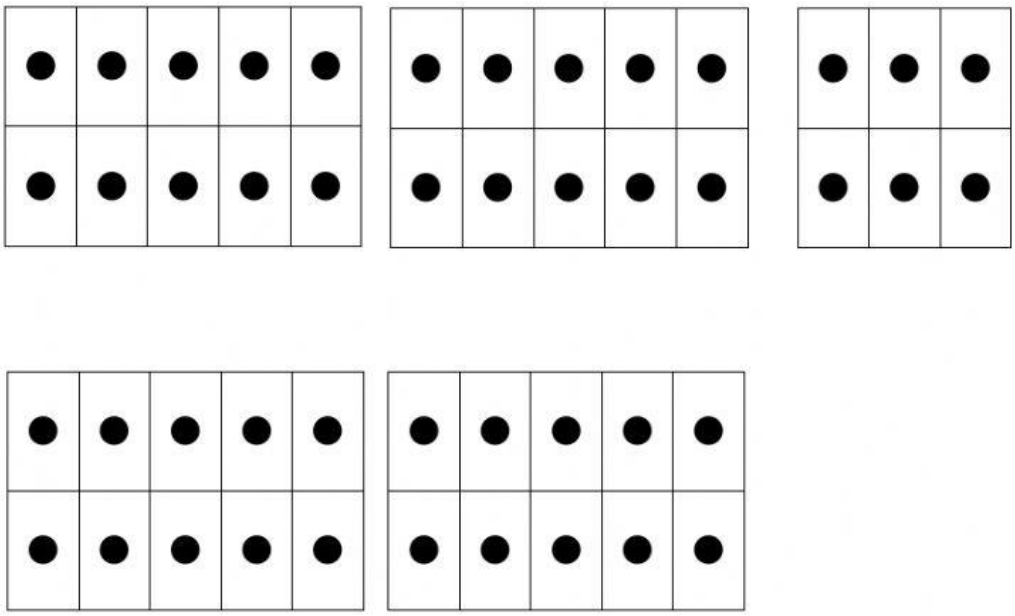

How many dots are there?

a. 49 b. 46 c. 40

LIVEWORKSHEETS