Codeyoung

Measure capacity and perform operations on capacity

Capacity Measurement

Find the volume of the juice in milliliters (mL) in the following measuring cups.

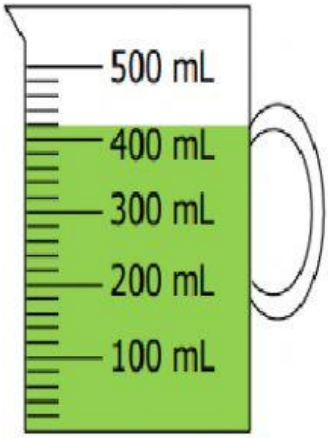

1) _____ mL

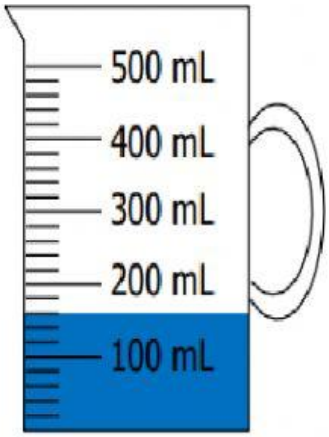

2) _____ mL

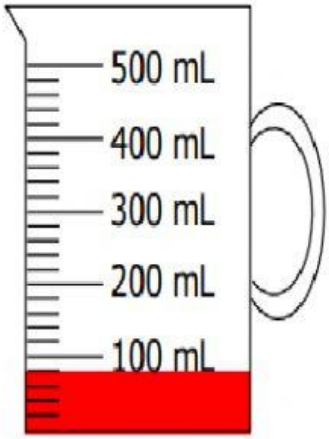

3) _____ mL

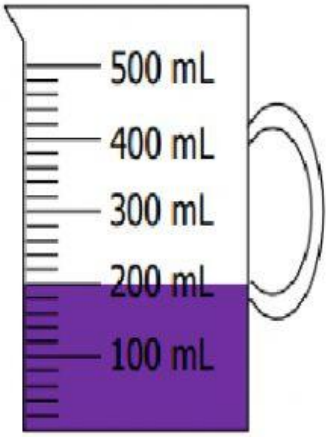

4) _____ mL

LIVEWORKSHEETS

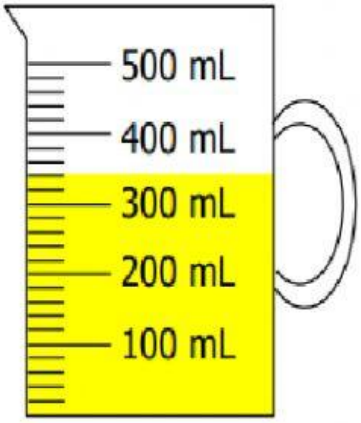

5) _____ mL

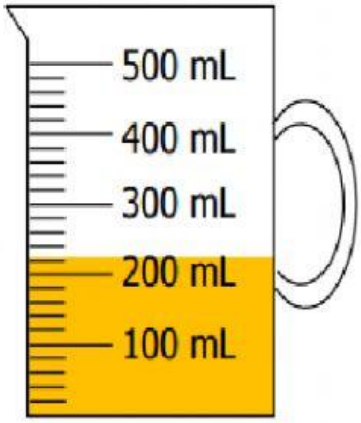

6) _____ mL

Does it hold more or less than 1 gallon? Choose the correct answer.

Hint: 1 gallon = 16 US cups

A coffee cup 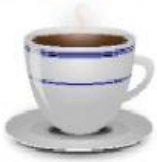	A teapot 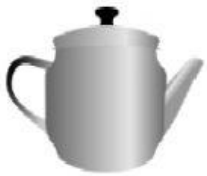	A bathtub 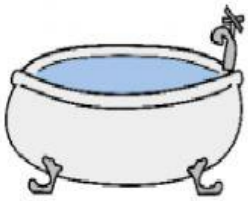
Less than / More than	Less than / More than	Less than / More than
A tube of sunscreen 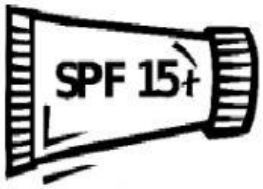	A mug 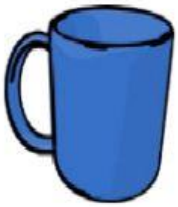	A yogurt cup 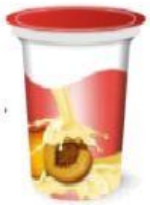
Less than / More than	Less than / More than	Less than / More than

LIVEWORKSHEETS