Codeyoung

Application_Grade-3_Time

Half Past, Quarter Past, and Quarter To

WHAT TIME IS IT?

Look and match

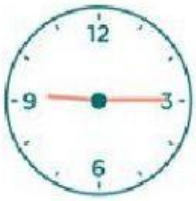

half past eleven

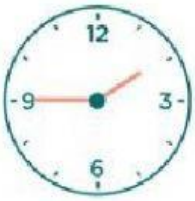

half past eight

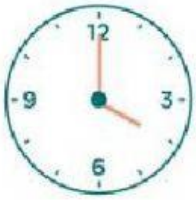

four o'clock

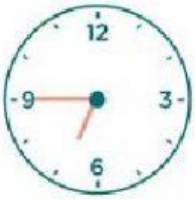

a quarter past twelve

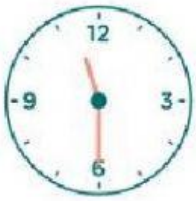

a quarter to two

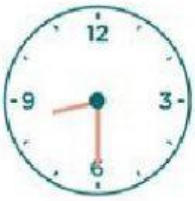

a quarter past nine

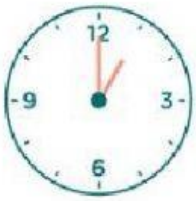

a quarter to seven

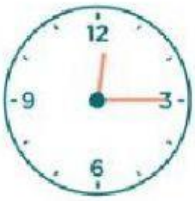

one o'clock

LIVEWORKSHEETS

Codeyoung

Write down the correct time in digital.

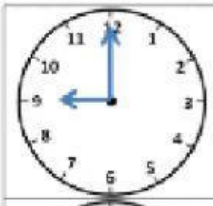	5 minutes later	9:05
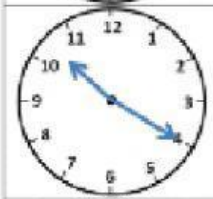	10 minutes earlier	
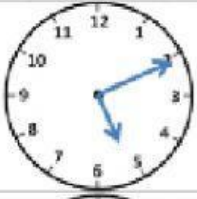	20 minutes later	
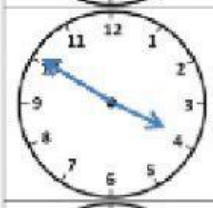	1 hour later	
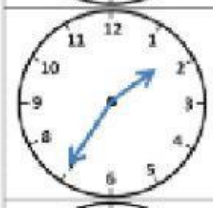	15 minutes earlier	
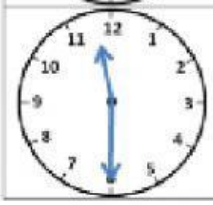	20 minutes earlier	

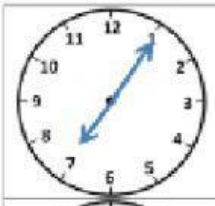	10 minutes earlier	
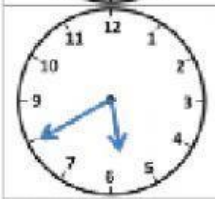	15 minutes later	
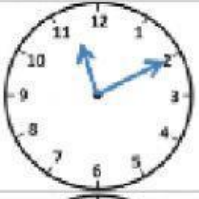	1 hour earlier	
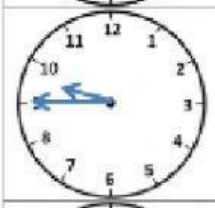	30 minutes later	
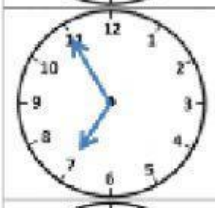	25 minutes earlier	
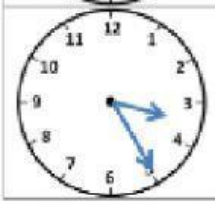	30 minutes earlier	

LIVEWORKSHEETS