Codeyoung

Advanced_Grade-3_Time

Reading and Writing Time off a Clock

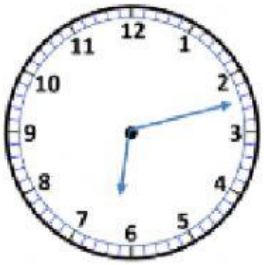

Draw lines to match the correct digital time to each clock.

8:28

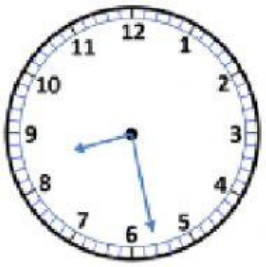

6:12

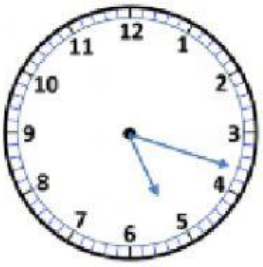

9:04

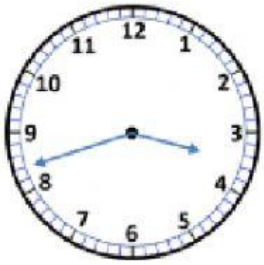

5:18

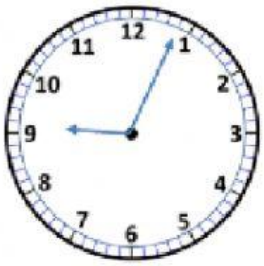

3:42

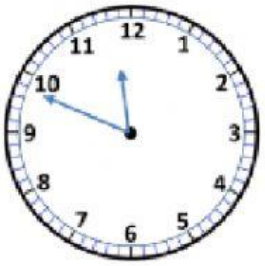

11:49

LIVEWORKSHEETS

Codeyoung

Write the correct time underneath each clock.

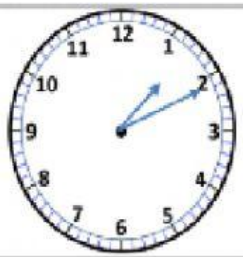	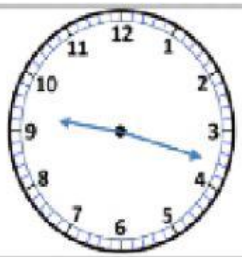	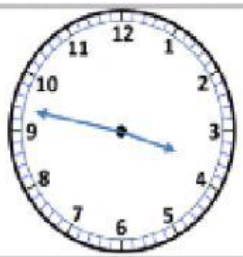	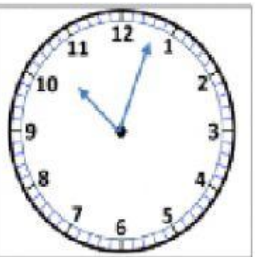
1:11			
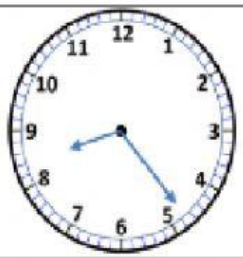	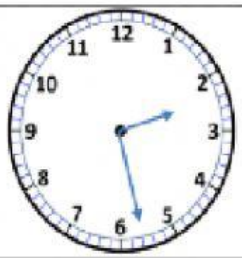	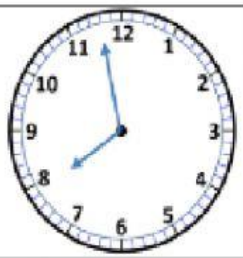	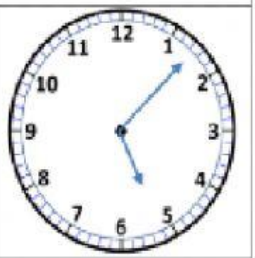
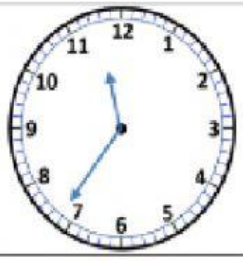	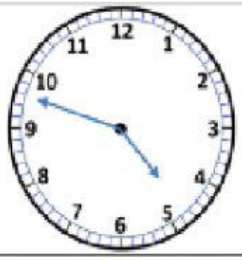	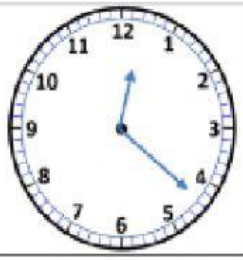	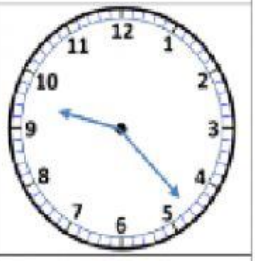
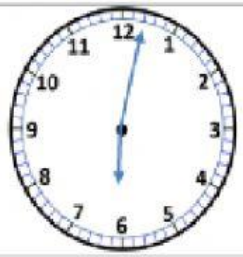	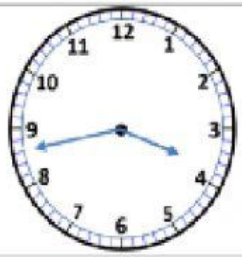	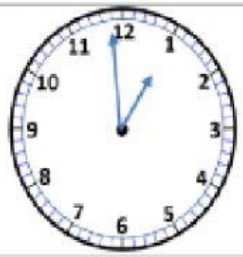	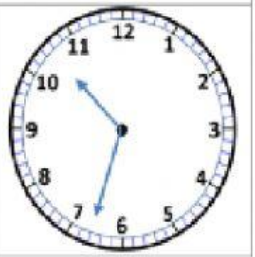

LIVEWORKSHEETS