Codeyoung

Advance_KinderGarden_Longest or Shortest

Write 1 to 3 to show the order from shortest to longest

1)

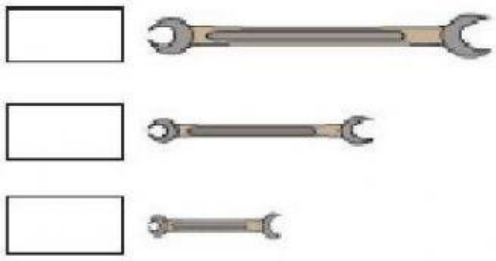

2)

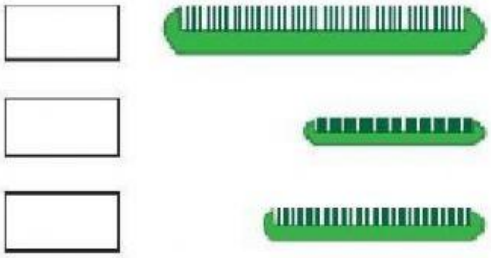

3)

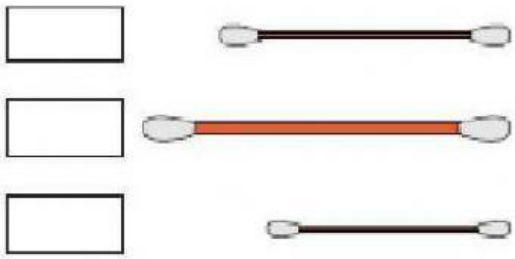

4)

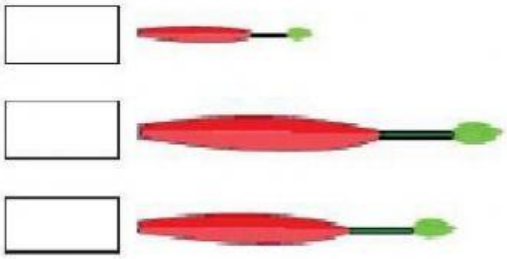

5)

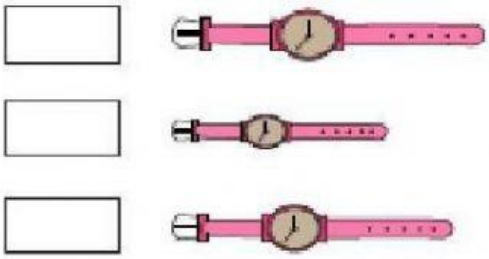

6)

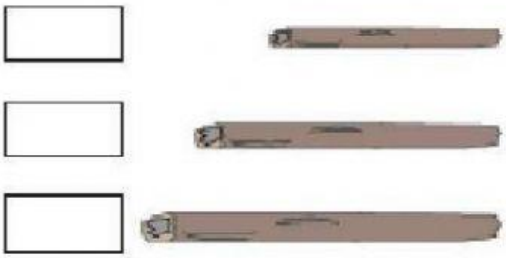

7)

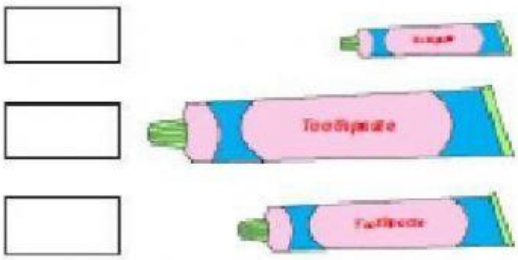

8)

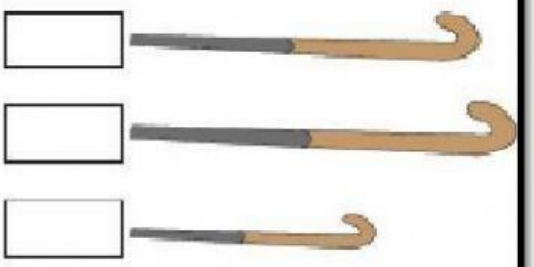

LIVEWORKSHEETS