Points, Lines, Rays, and Angles

Name:_____ Date:_____

Grade:_____ Criterion Test:___/___=_____%

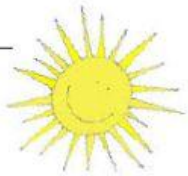

Using the word box below, label each geometric shape! You may use a word more than once!

Word BOX

Point Ray Line Line Segment

Right Angle Acute Angle Obtuse Angle

_____	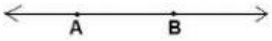 _____	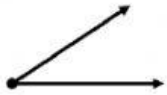 _____
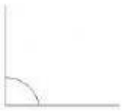 _____	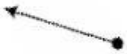 _____	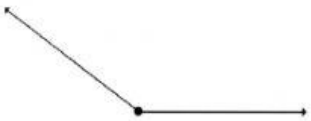 _____
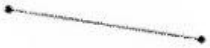 _____	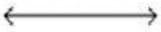 _____	_____

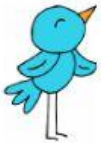

LIVEWORKSHEETS