WorkAbilities
A Transition Center for Adolescents and Adults with Special Needs
Blk 7 Lot 1 , Ledesco Village, Brgy. Tabuc Suba, La Paz, Iloilo City
(033) 330-3869 | www.fb.com/workabilitiesph | workabilities@gmail.com

Name_____

Date _____

Type your answer in the box: What do you call this measurement tool/procedure?

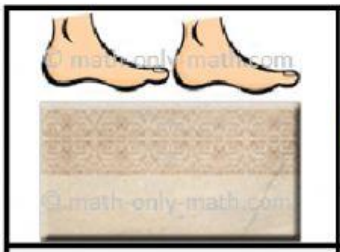	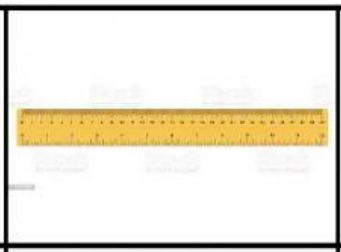	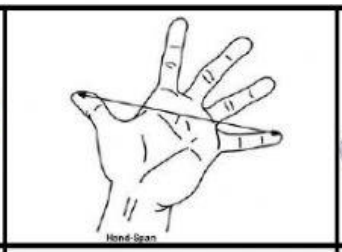	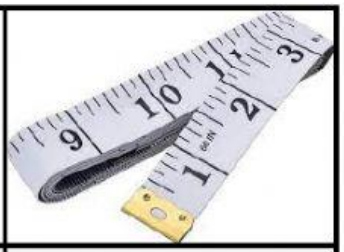

Choose your answer from the box: What measuring tool can you use in the following pictures?

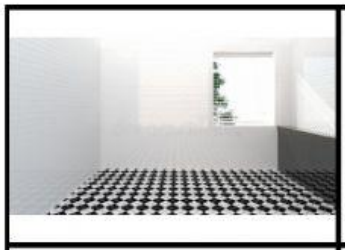	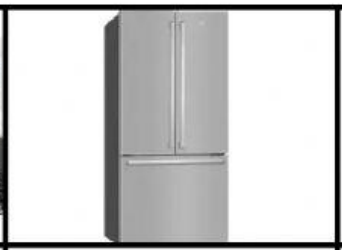	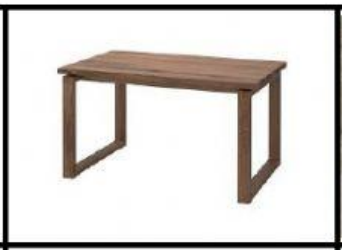	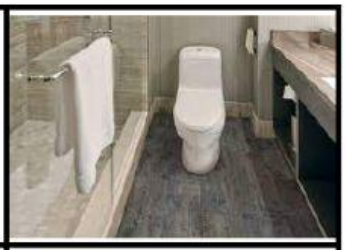

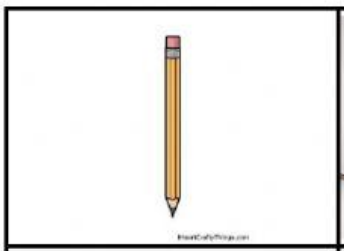	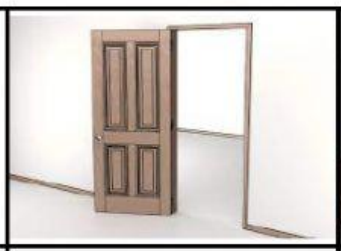	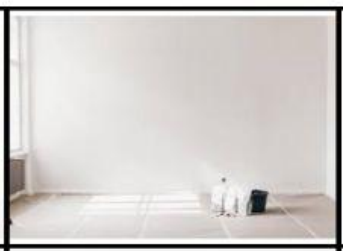	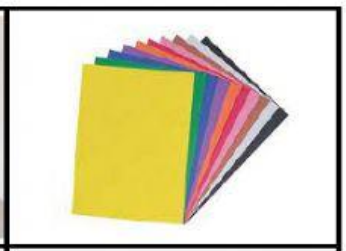

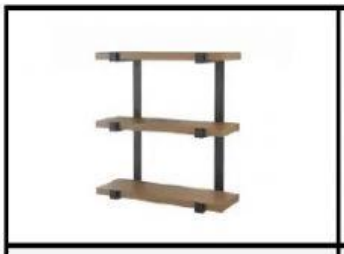	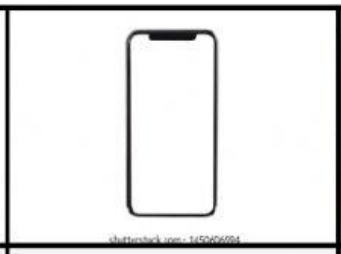	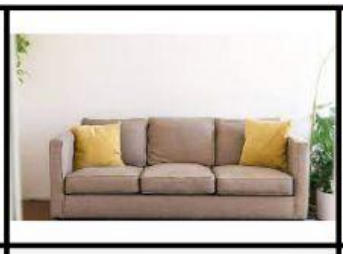	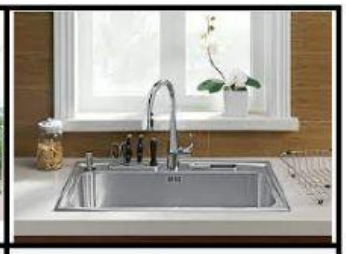

LIVEWORKSHEETS

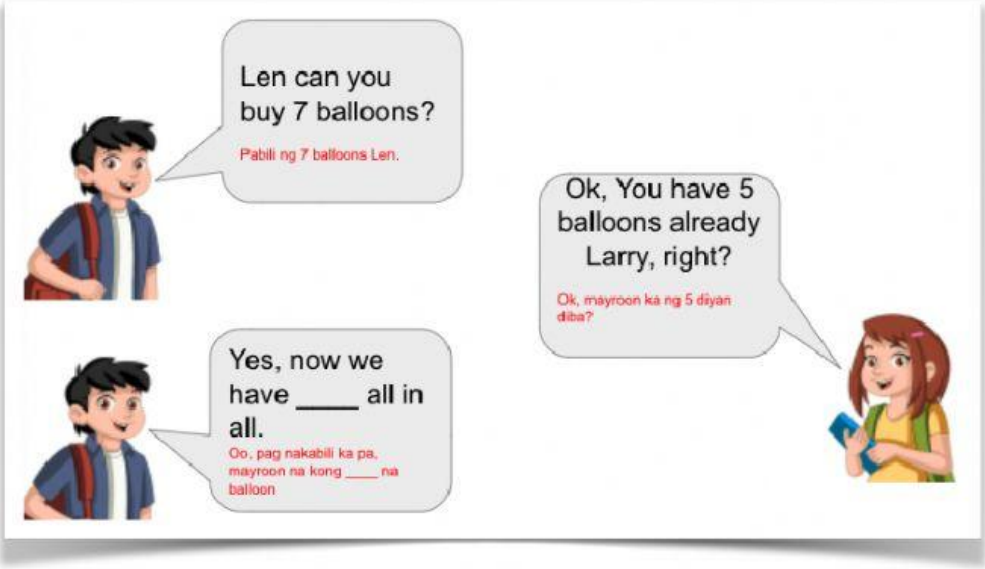

Choose the correct operation to use in the following scenario and solve for the correct answer:

Equation:

Answer:

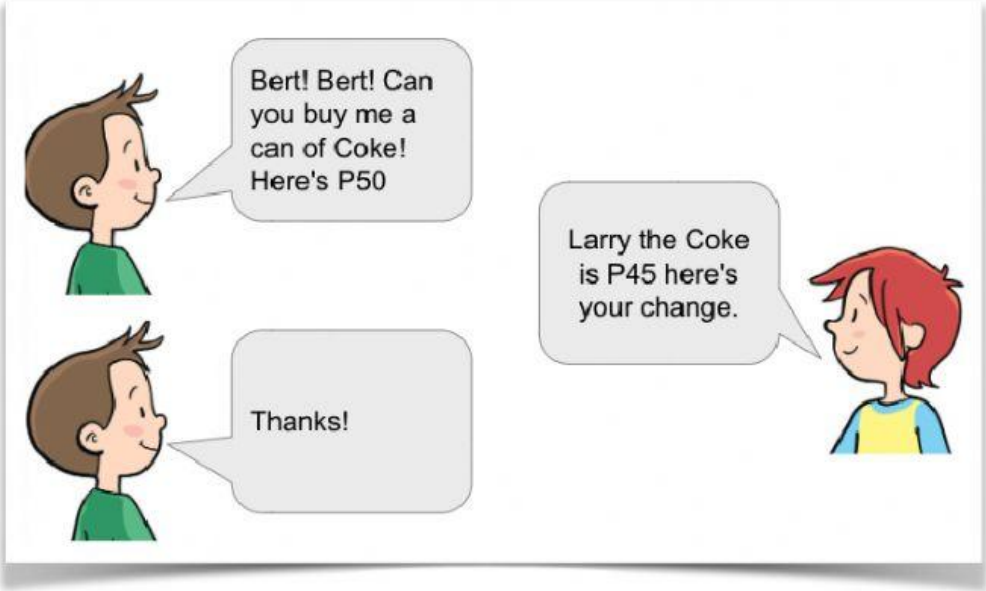

Equation:

Answer:

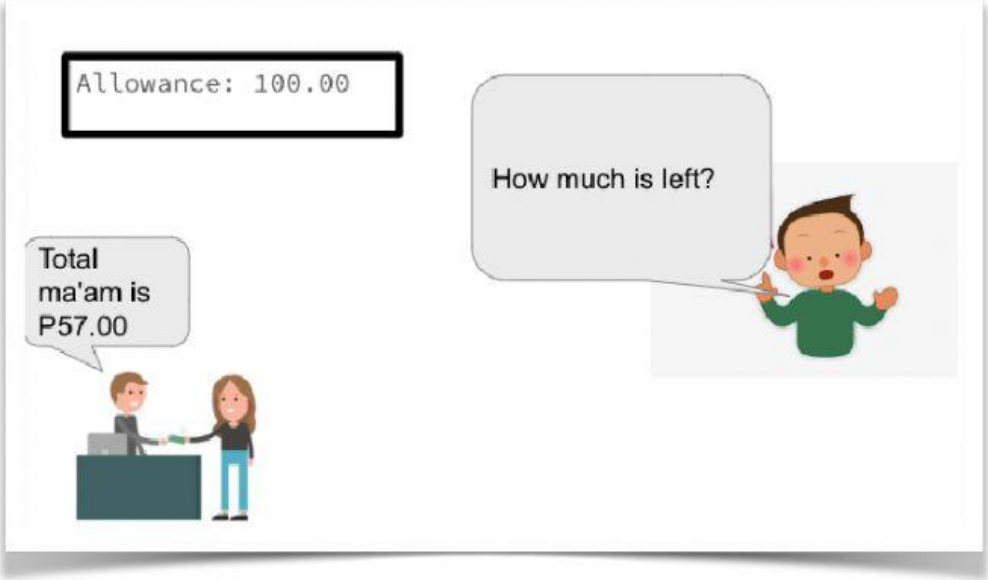

Equation:

Answer:

LIVEWORKSHEETS

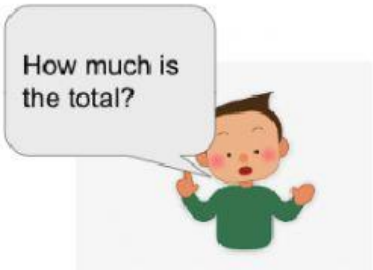

Chicken Nuggets P125.00

Fried Chicken with Rice P100.00

Hamburger P75.00

Equation:

Answer:

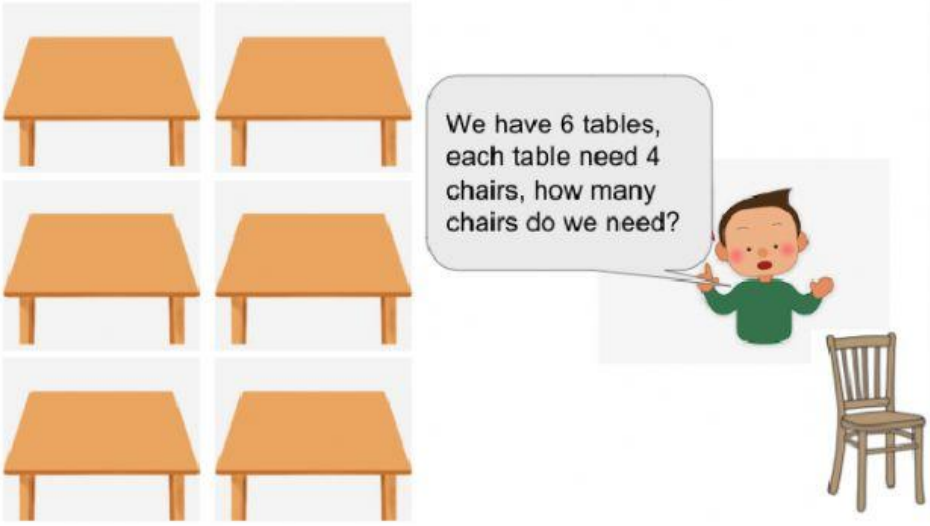

Equation:

Answer:

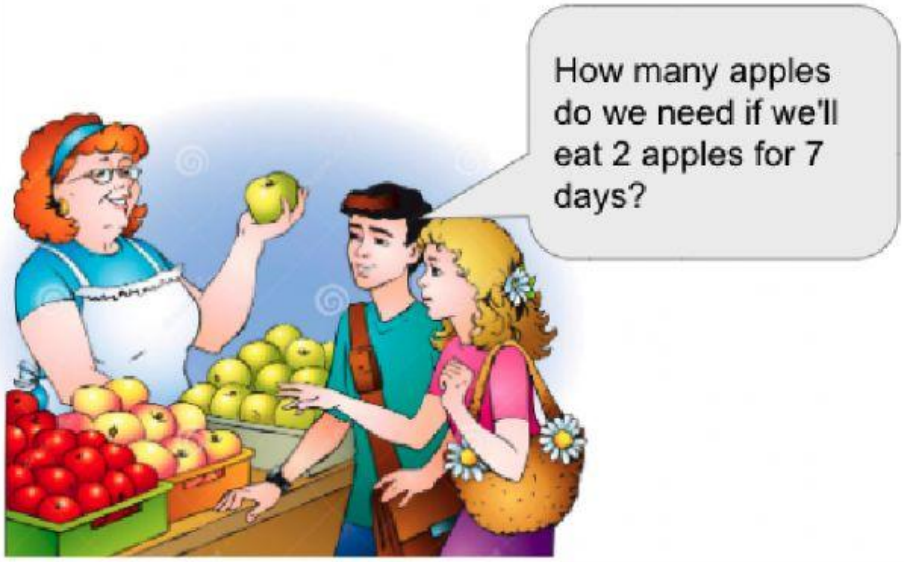

Equation:

Answer:

LIVEWORKSHEETS