Calculate Angles – Show the Skill

Name _____ Date _____

Calculate the angles in degrees. Do not try to measure, because the pictures are not exact.

1	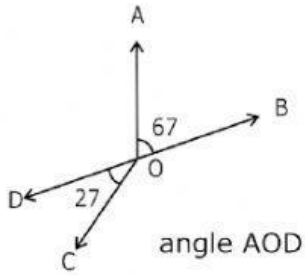 angle AOD =	2	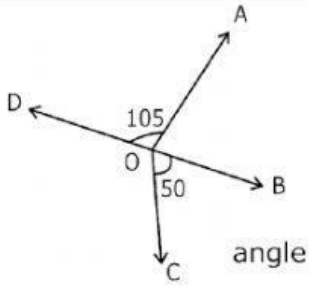 angle AOB =
3	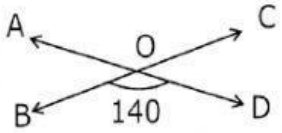 angle AOC =	4	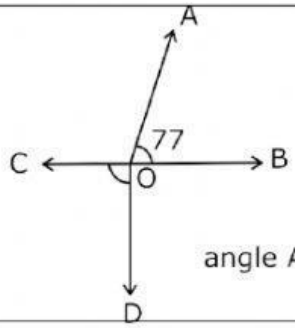 angle AOC =
5	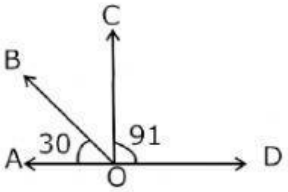 angle BOC =	6	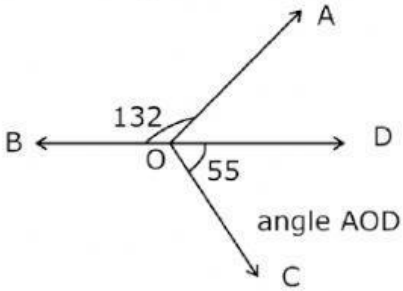 angle AOD =
7	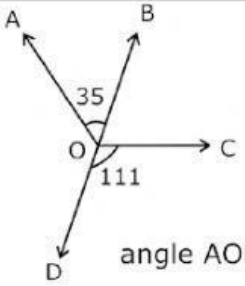 angle AOD =	8	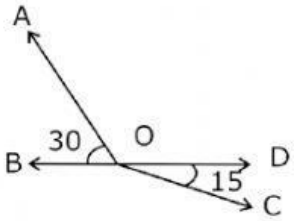 angle AOD =

© EasyTeacherWorksheets.com

LIVEWORKSHEETS