BTC Formation School Inc.

Grand Terrace Subdivision
Casili, Consolacion, Cebu

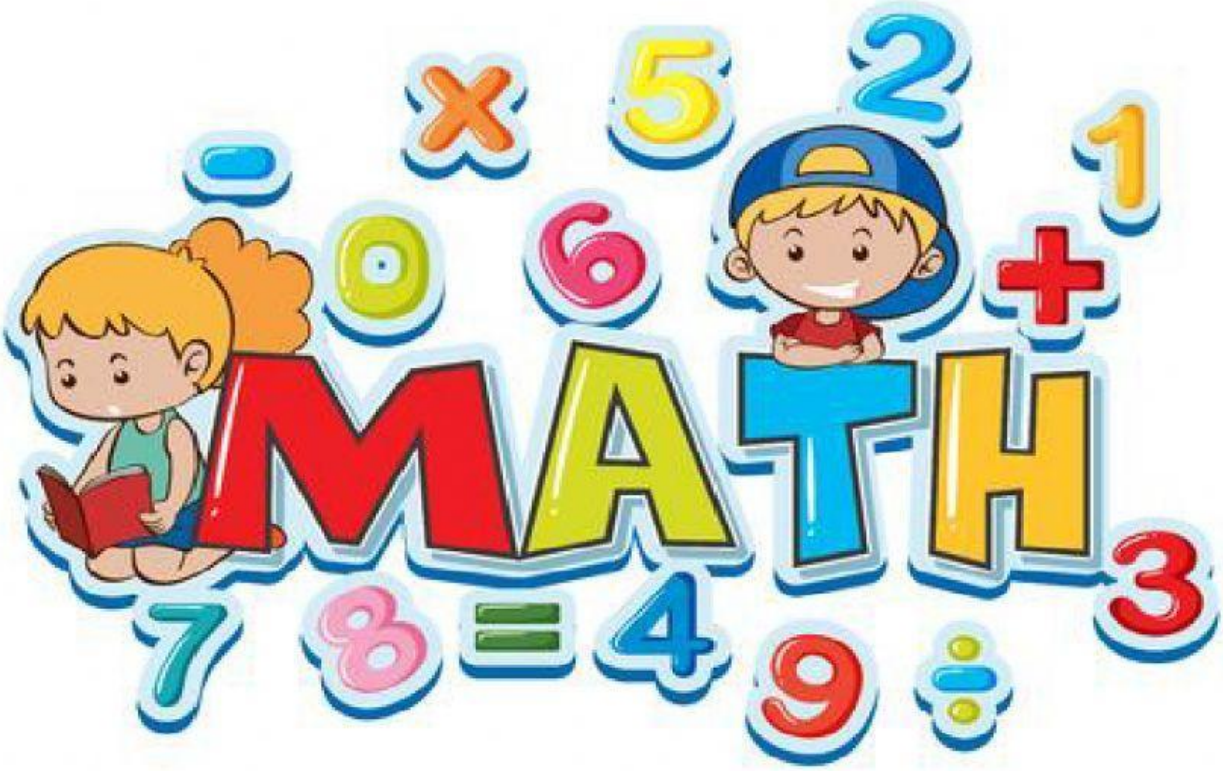

1

LIVEWORKSHEETS

ACTIVITY 1

A. Skip count by 2s. Then, type the total number of objects in each set.

1.

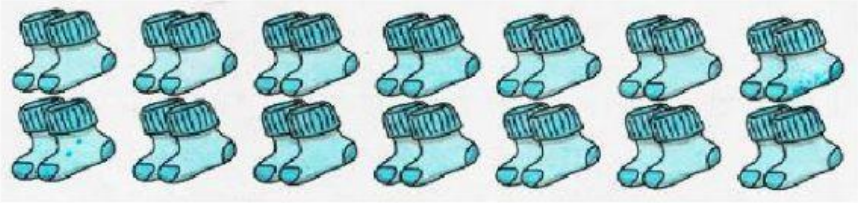

How many socks?

2.

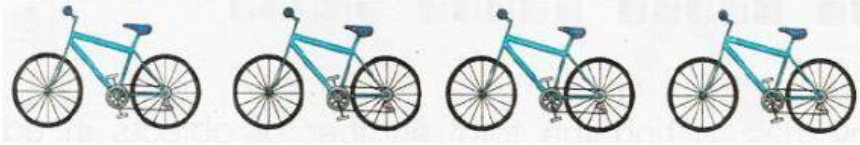

How many wheels?

3.

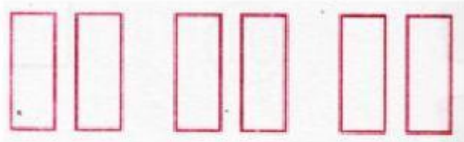

How many rectangles?

4.

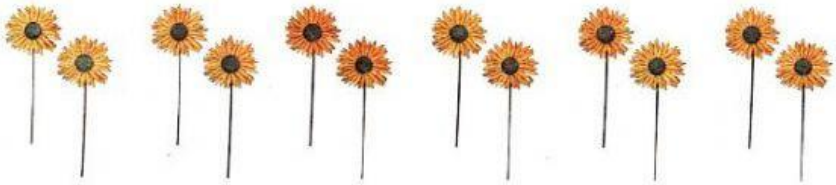

How many flowers?

B. Skip count by 5s. Then, type the total number of objects in each set.

5. 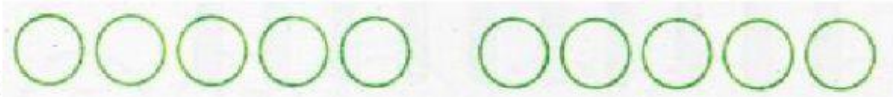

6. 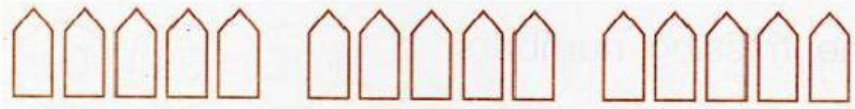

7. 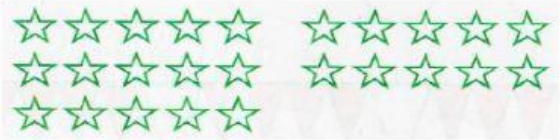

8. 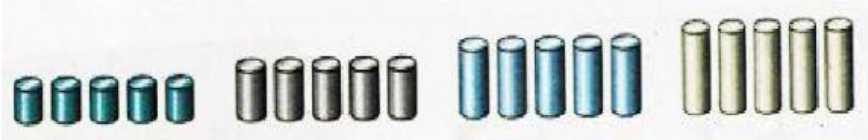

LIVEWORKSHEETS

C. Skip count by 10s to find the total number of objects in each set. type your answer in the box.

9. 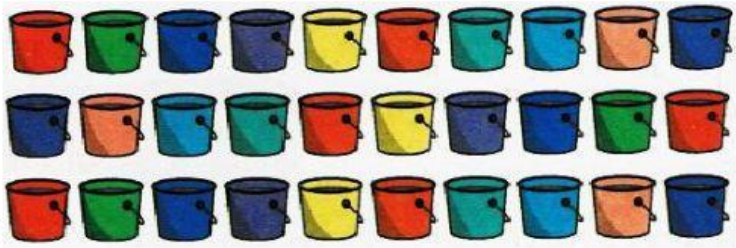

10. 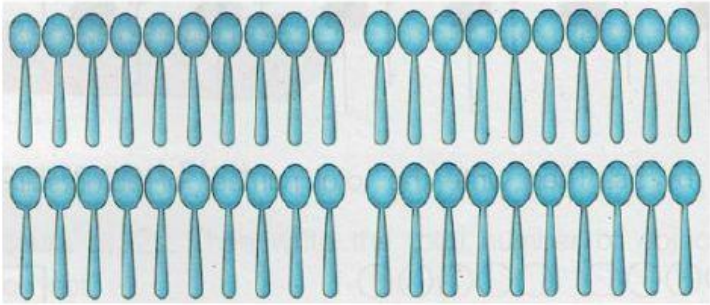

ACTIVITY 2

Skip count to find the missing numbers

1. 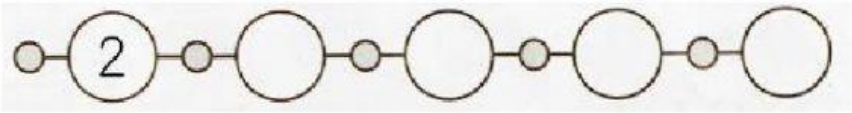

2. 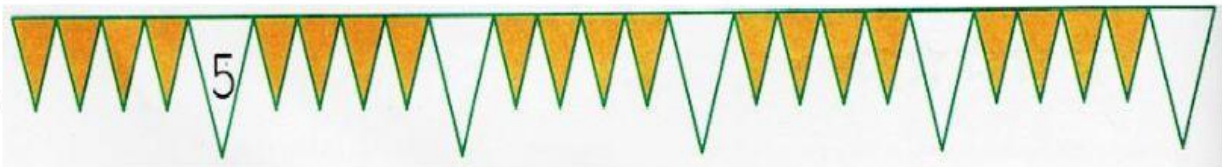

3. 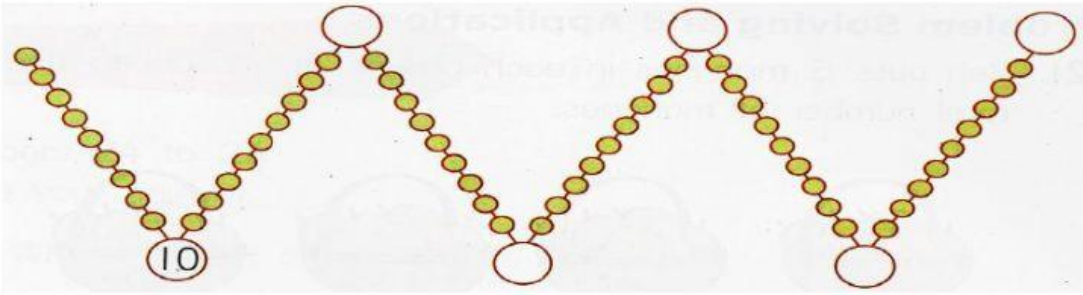

4. | 5 | 10 | | |
|---|---|---|---|

LIVEWORKSHEETS

ACTIVITY 3

Read the problem carefully. Write the correct answer on the blank.

1.

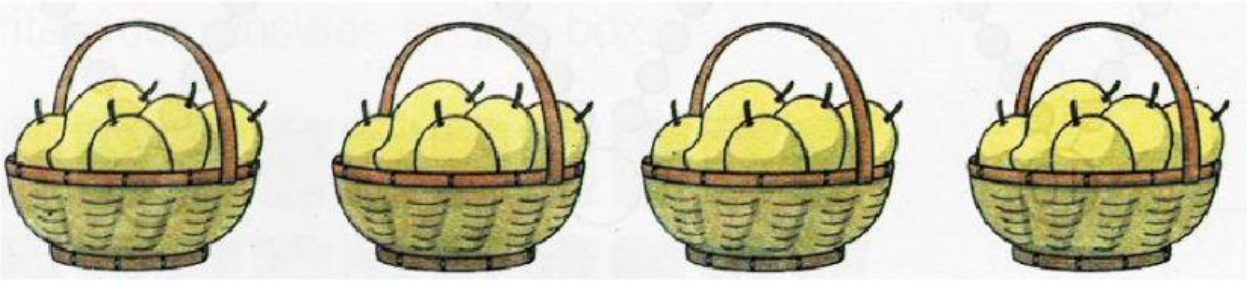

Ben puts 5 mangoes in each basket. Skip count to find the total number of mangoes.

_____

2.

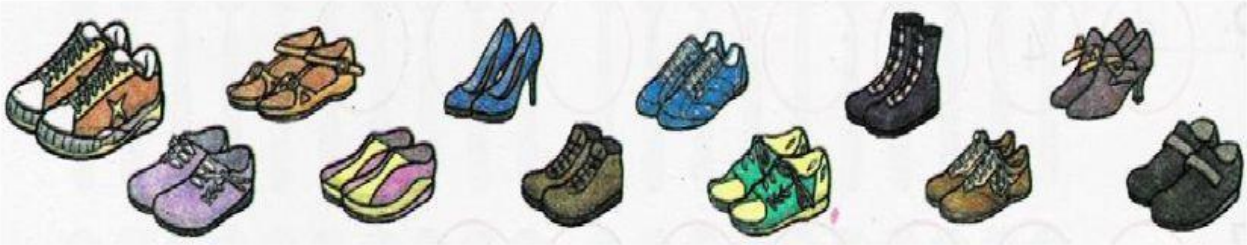

Luis helped his father clean the pairs of shoes shown below. How many shoes did they clean?

_____

3.

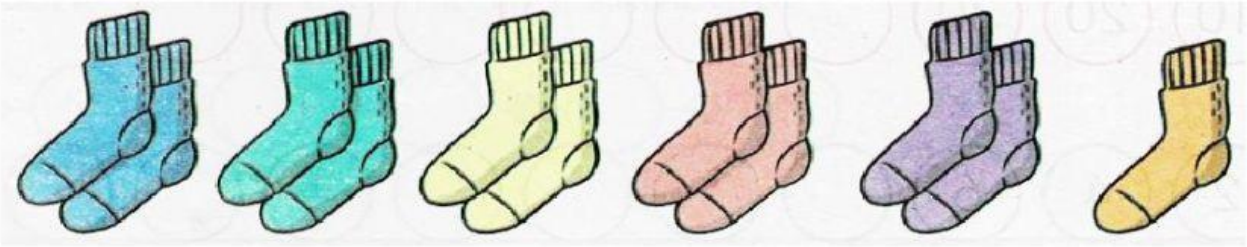

Ella skip counted to find the total number of socks in her drawer. How many socks are in her drawer?

_____

LIVEWORKSHEETS