Name -			
Phase 1– Foundation Numeracy **Class Worksheet -35**			
Stage-	Beginner	Grade-	1
Conceptual Area -	Geometry	Topic-	Spatial understanding (2 D Shapes, 3D shapes, Straight Line, Curved Line, Plain and Curved Surfaces)

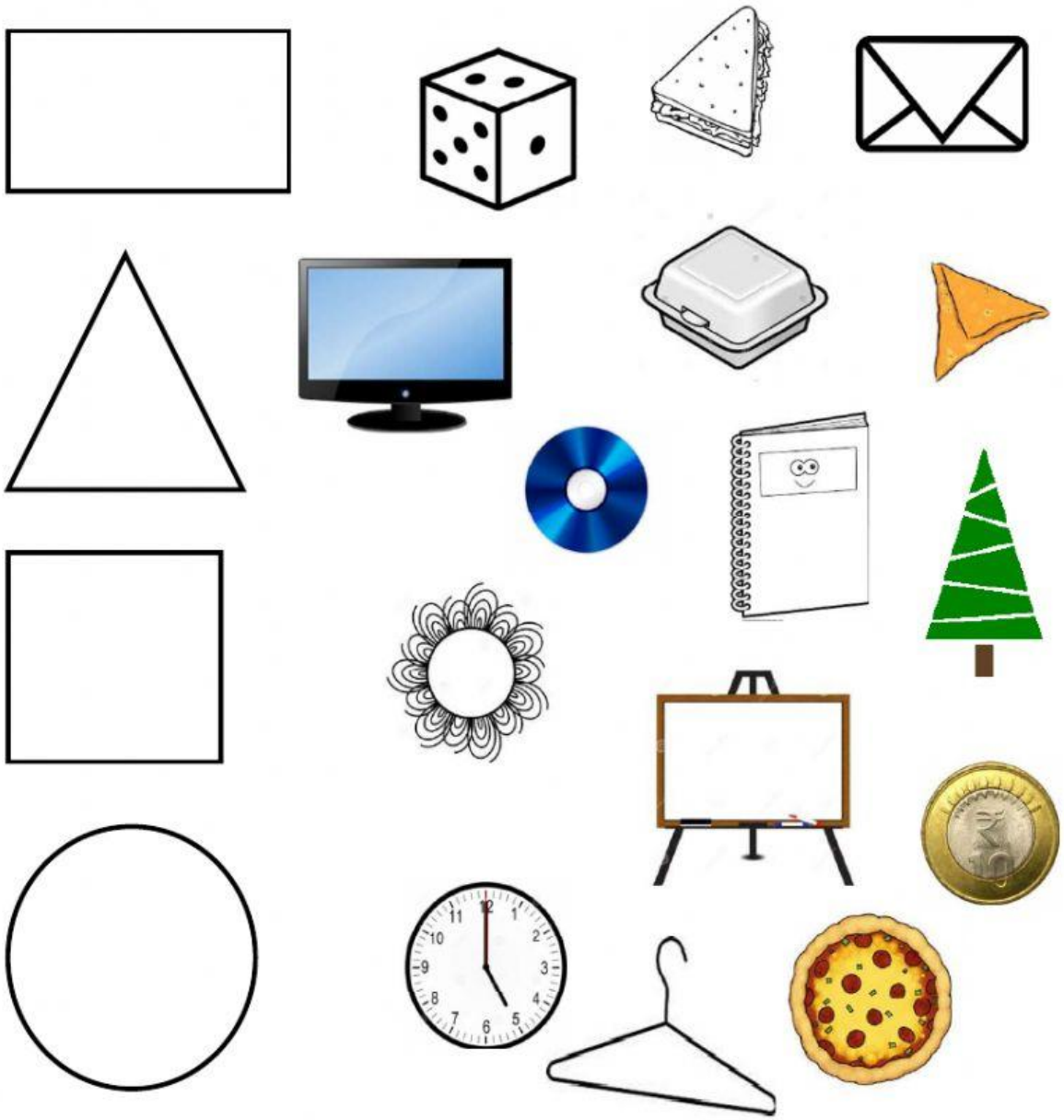

A. Match the following items to the given shapes

LIVEWORKSHEETS

LEARNING LINKS FOUNDATION

WORKSHEET

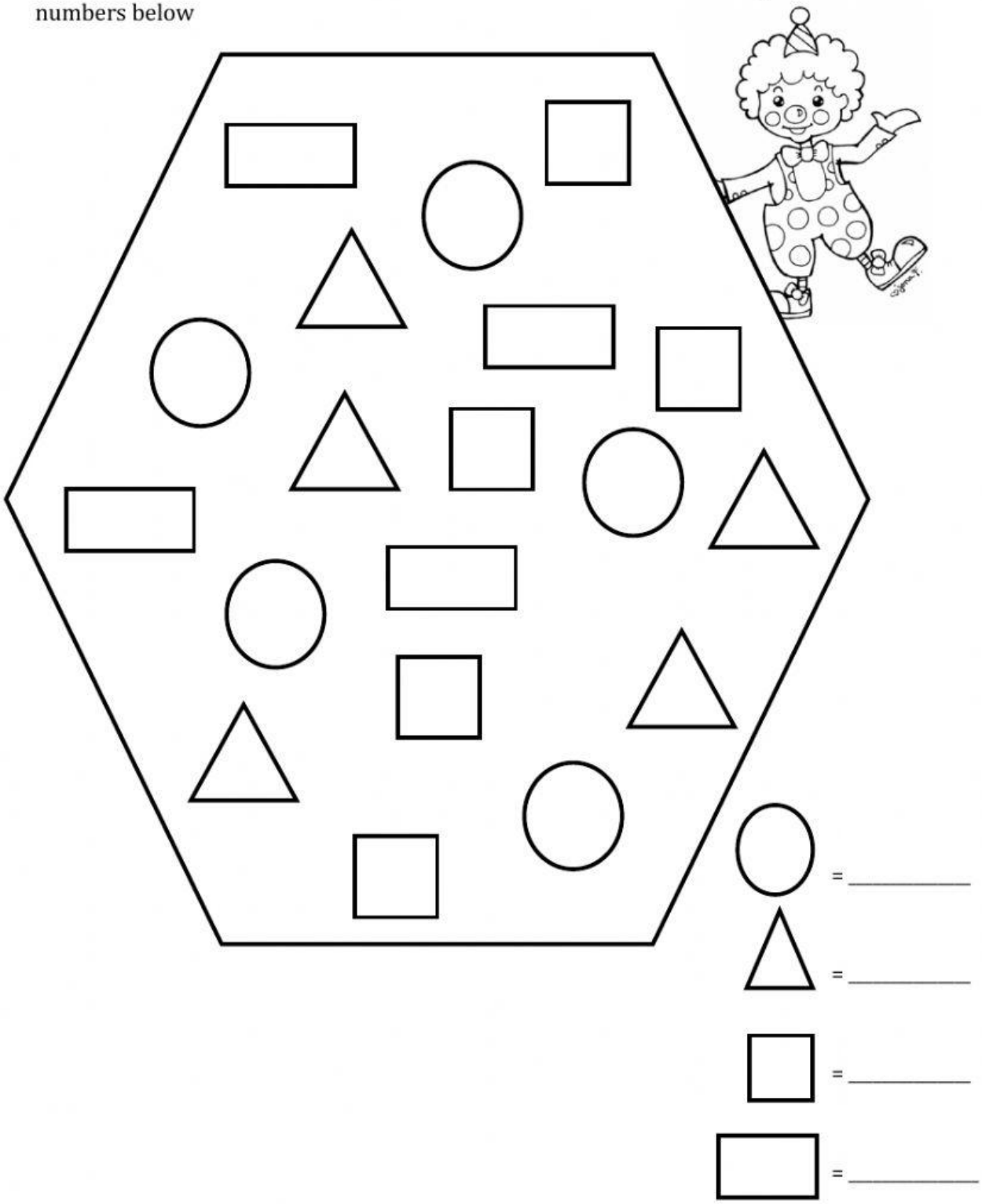

B. Sort the shapes by putting a outlining the **SQUARES** with RED, **CIRCLES** with GREEN, **TRIANGLES** with BROWN and **RECTANGLES** with BLUE. Count the shapes and write the numbers below

= _____

= _____

= _____

= _____

 ©Learning Links Foundation

LIVEWORKSHEETS