Name: _____

Measuring Centimeters

Measure each object with the ruler shown. Round to the nearest centimeter.

a.

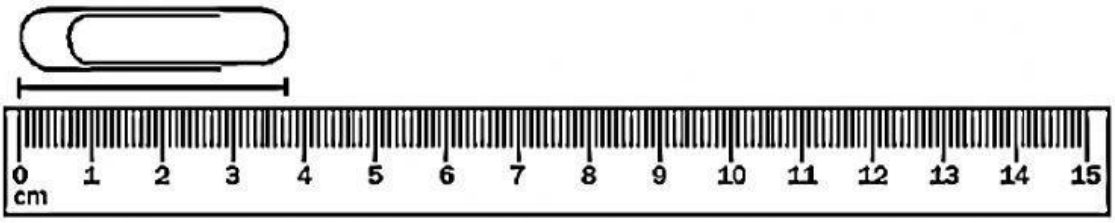

_____

b.

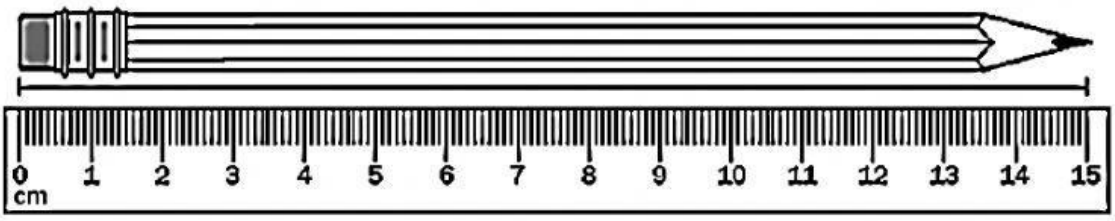

_____

c.

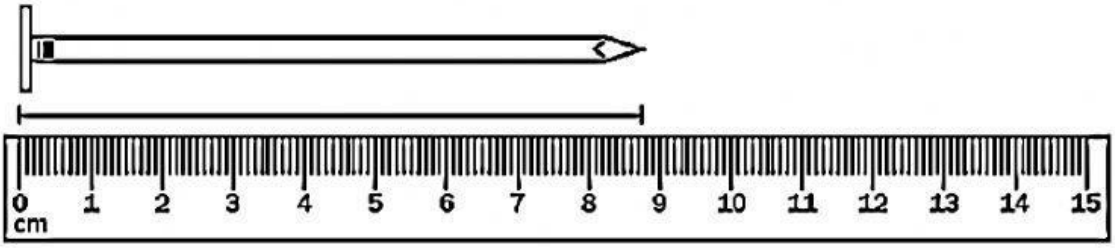

_____

d.

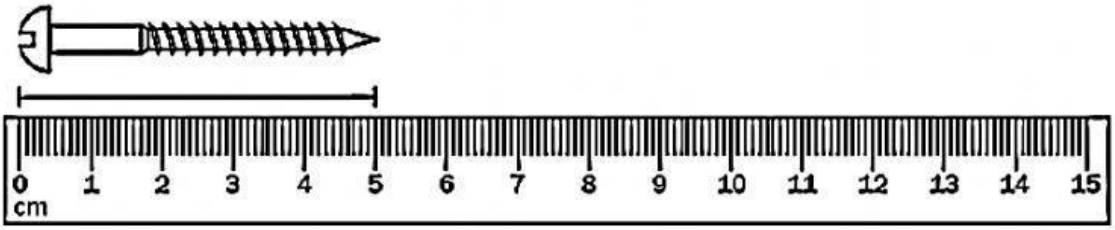

_____

Fill in the proper unit (cm or m) for each of the measurements below.
Hint: 1 meter = 100 centimeters

Length of a carrot: 32 _____ 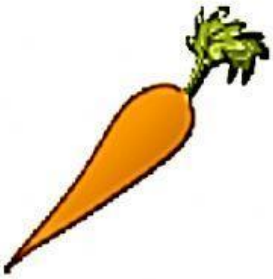	Height of a shaker: 8 _____ 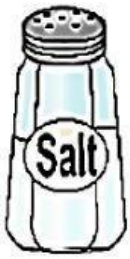
Length of a dump truck: 11 _____ 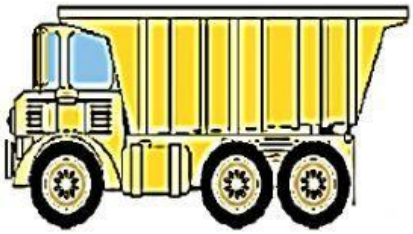	Length of a swimming pool: 40 _____ 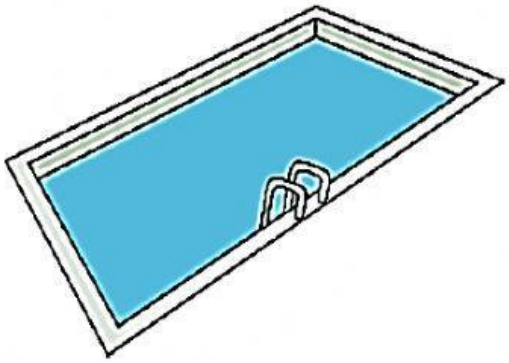
Length of a shovel: 1 _____ 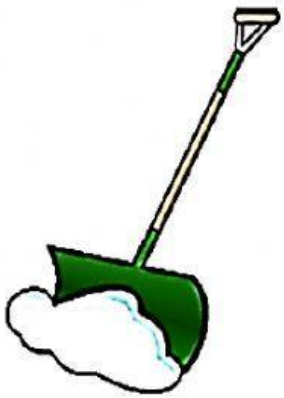	Width of a house: 15 _____ 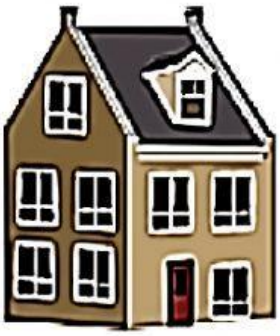