Cambridge Assessment International Education

Cambridge International School

Cambridge Primary Programme

CAMBRIDGE PRIMARY MATHEMATICS 1

REVISION 3

Name: _____ **Date:**_____ **Class:** _____

Part 1. Look at the shapes and choose the correct words.

1.

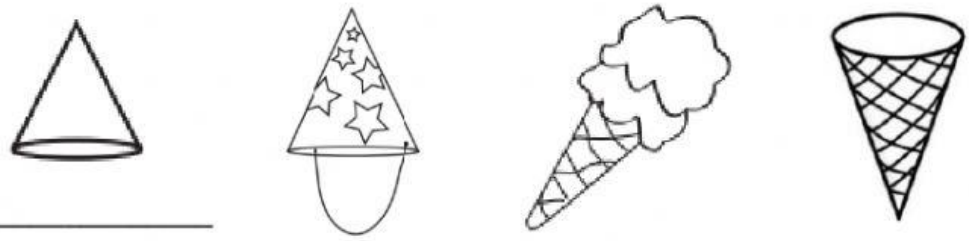

_____

2.

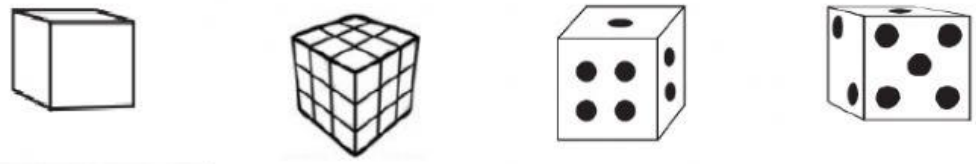

_____

3.

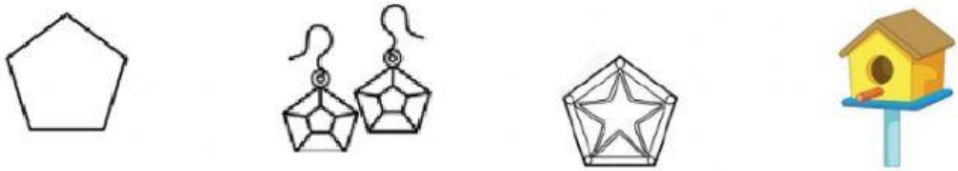

_____

4.

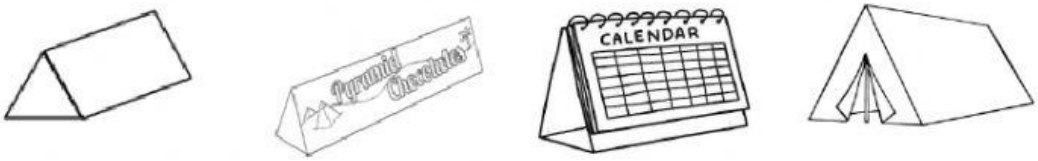

_____

5.

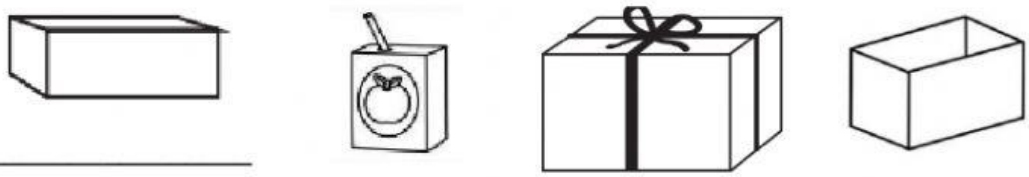

_____

LIVEWORKSHEETS

Part 2. Choose the correct answer.

1. Which holds the least?

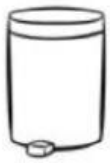

A.

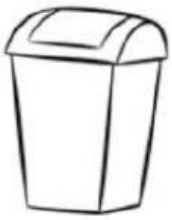

B.

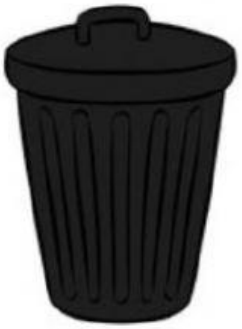

C.

2. What's next?

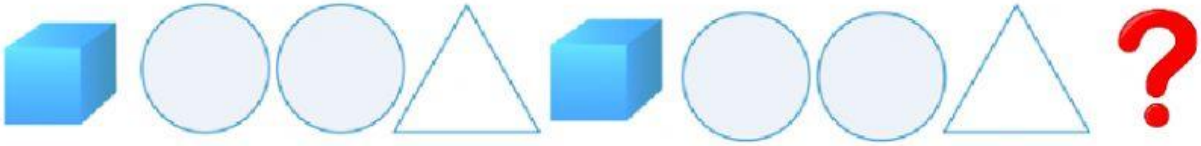

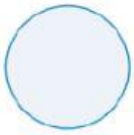

A.

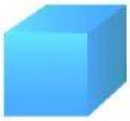

B.

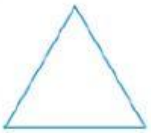

C.

3. Which has the biggest capacity?

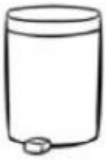

A.

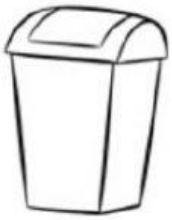

B.

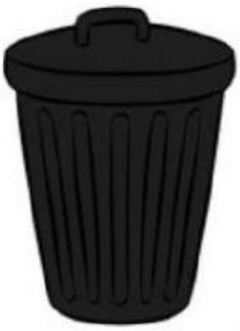

C.

LIVEWORKSHEETS

4. Which has the smallest capacity?

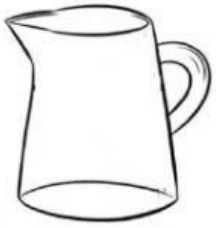

A.

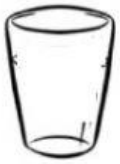

B.

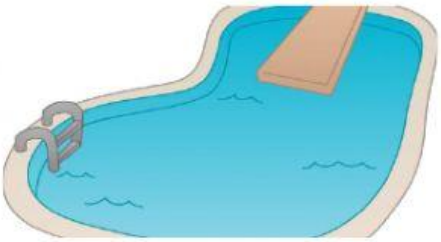

C.

5. Which holds the least?

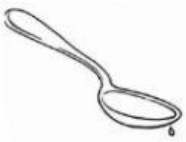

A.

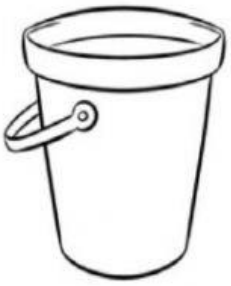

B.

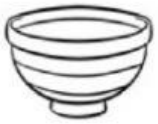

C.

Part 3.

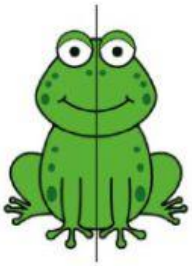

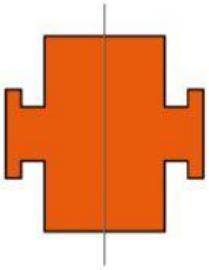

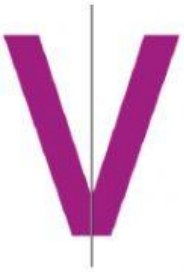

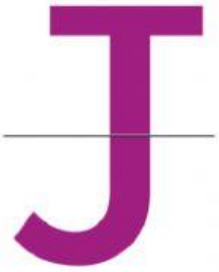

Look and write Yes or No.

Is it symmetrical?

_____ _____ _____ _____

LIVEWORKSHEETS

Part 4: Read and write 1, 2, 3, 4 under each picture.

1.

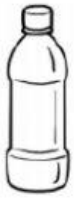

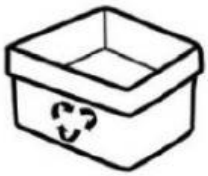

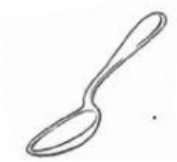

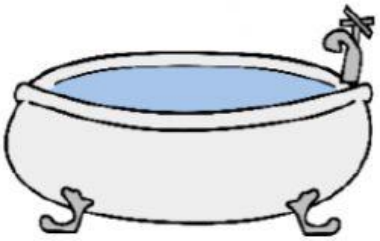

Order the objects from the smallest capacity to the biggest capacity.

2.

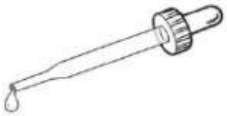

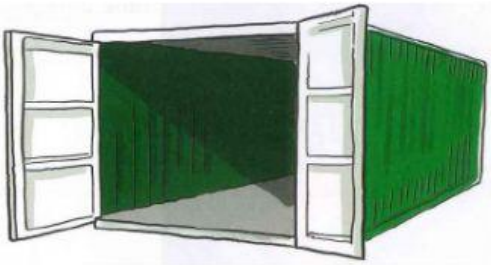

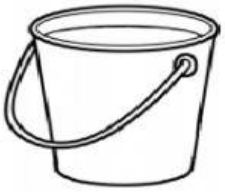

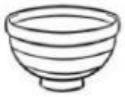

Order the objects from the biggest capacity to the smallest capacity.

Part 5. Order the numbers.

a.

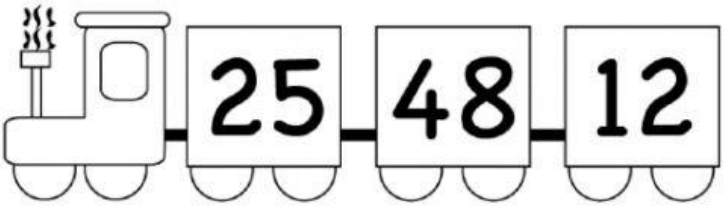

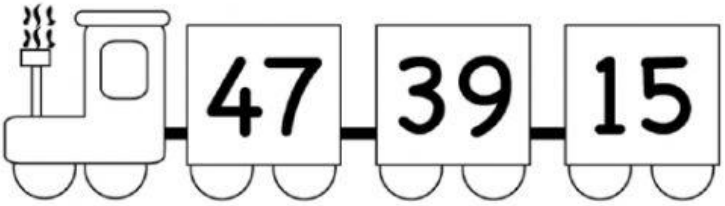

From the biggest to the smallest

LIVEWORKSHEETS

b.

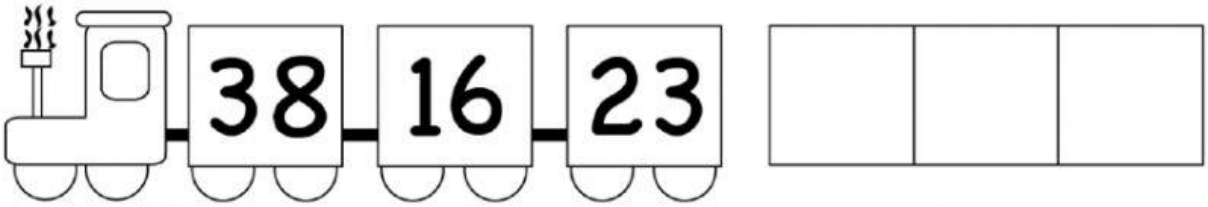

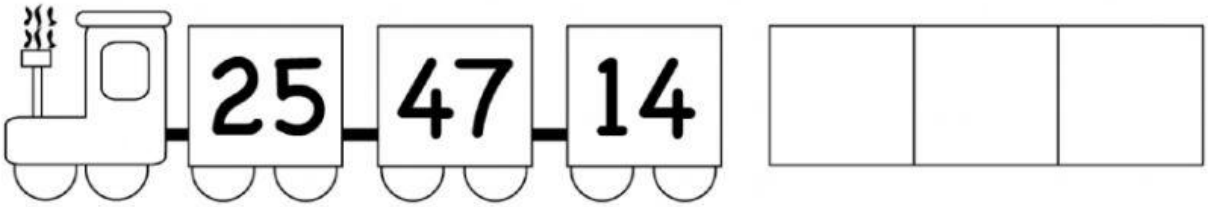

From the smallest to the biggest

Part 6.

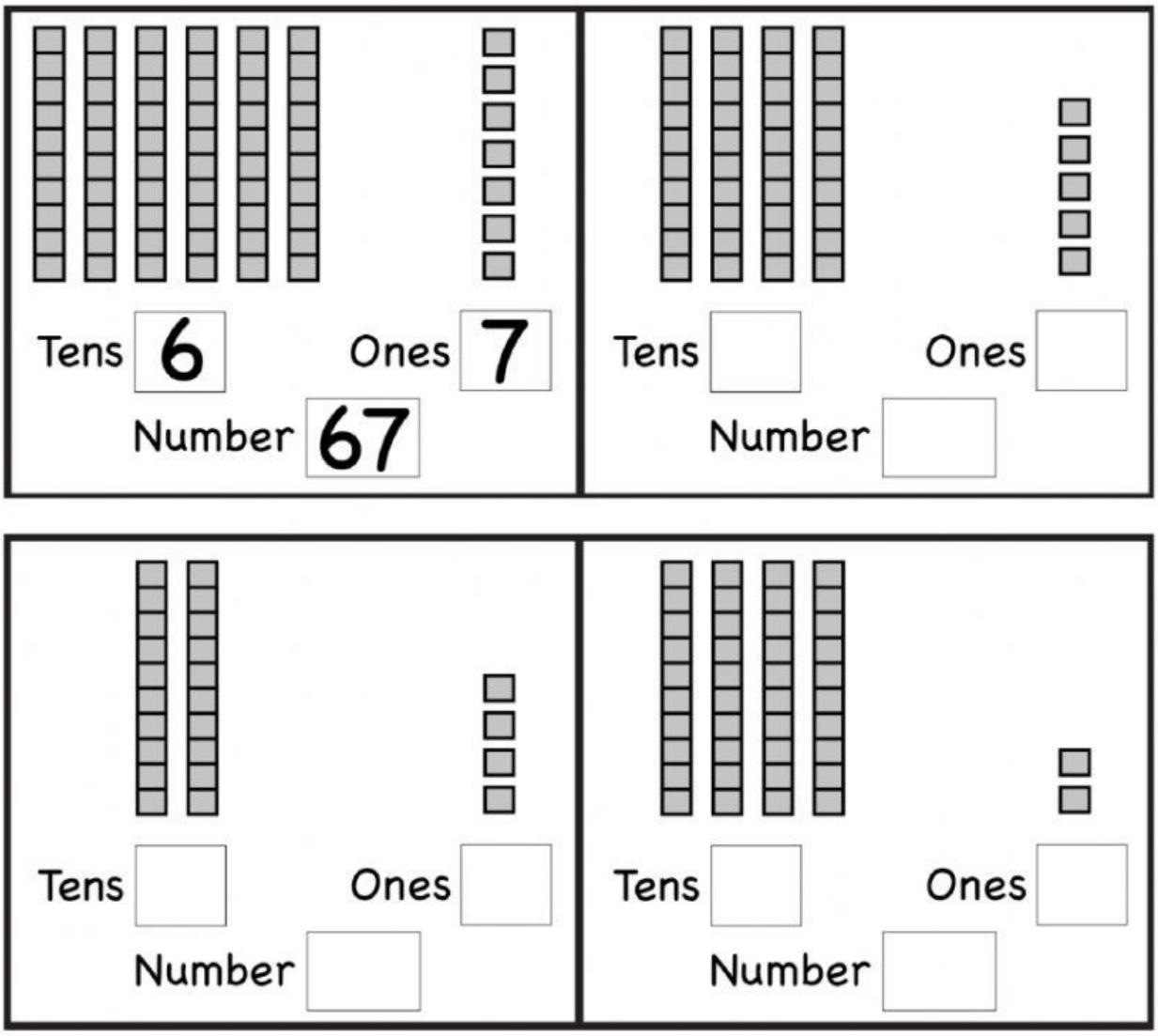

What are these numbers?

LIVEWORKSHEETS