Nome :	

1. Escreva o número representado pelas peças do Material Dourado:

a)

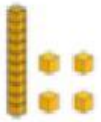

b)

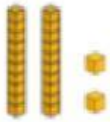

c)

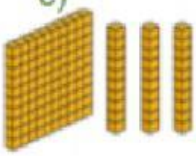

d)

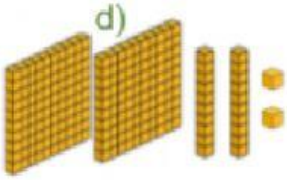

e)

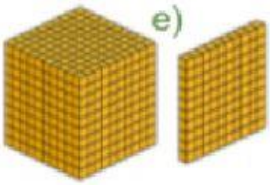

2. Complete cada espaço referente ao Material Dourado e escreva quantos cubinhos foram necessários para preenche-lo.

a)

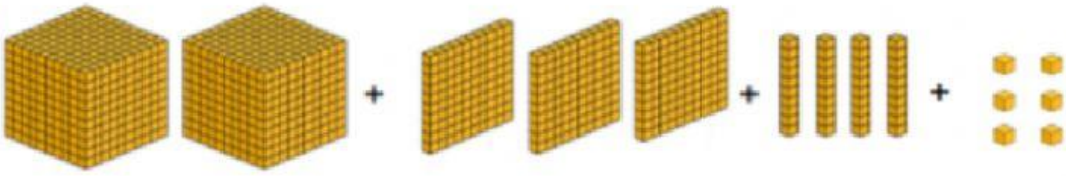

b)

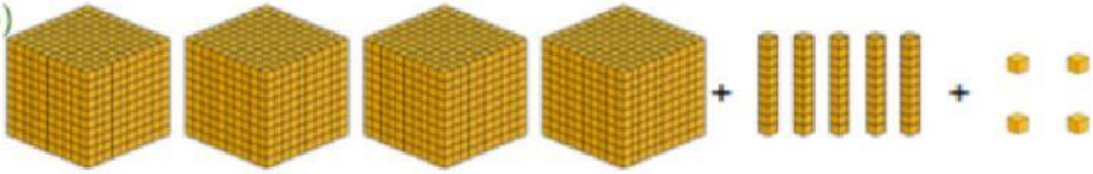

3.

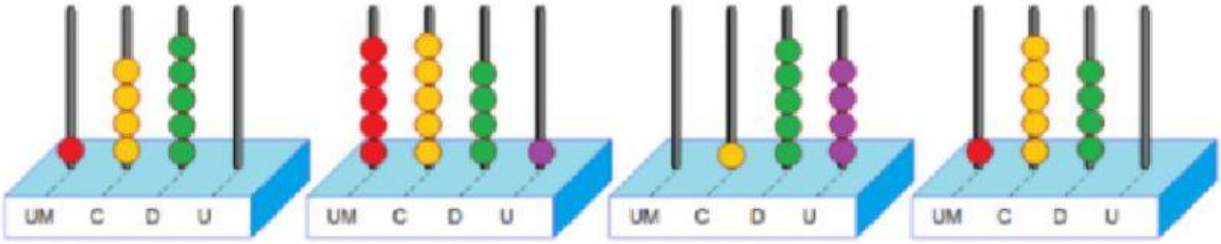

Escreva utilizando algarismos, os números representados nos ábacos a seguir:

LIVEWORKSHEETS